FOR OFFICIAL USE

National Qualifications 2023

Mark

X855/76/01 Photography

MONDAY, 24 APRIL

9:00 AM – 10:00 AM

X855760 1

Fill in these boxes and read what is printed below.

Full name of centre

Town

Forename(s)

Surname

Number of seat

Date of birth

Day

Month

Year

Scottish candidate number

Total marks — 30

SECTION 1 — MULTIPLE CHOICE — 10 marks

Attempt ALL questions.

SECTION 2 — ANALYSIS — 20 marks

Attempt BOTH questions.

Write your answers clearly in the spaces provided in this booklet. Additional space for answers is provided at the end of this booklet. If you use this space you must clearly identify the question number you are attempting.

Use **blue** or **black** ink.

Before leaving the examination room you must give this booklet to the Invigilator; if you do not, you may lose all the marks for this paper.

SQA ©

X855760101

MARKS | DO NOT WRITE IN THIS MARGIN

SECTION 1 — MULTIPLE CHOICE — 10 marks

Attempt ALL questions

Tick (✓) one box in each question.

1. Which image was taken using the highest f-number setting? **1**

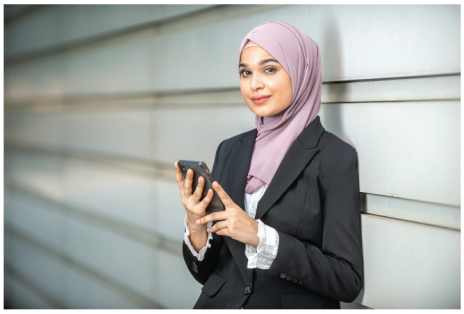

☐

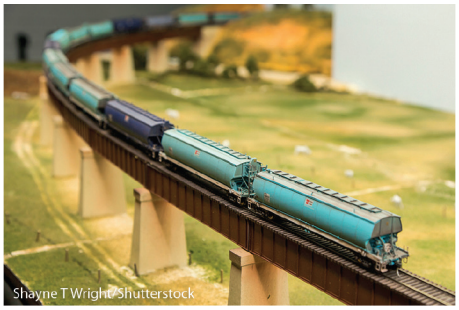

☐

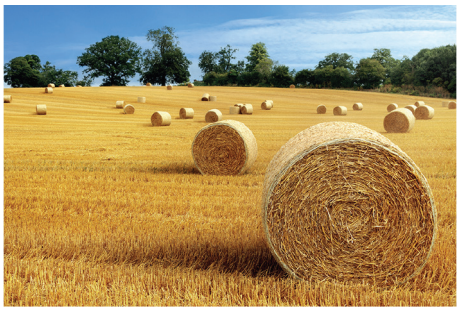

☐

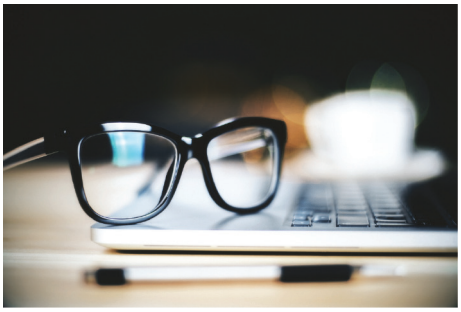

☐

2.

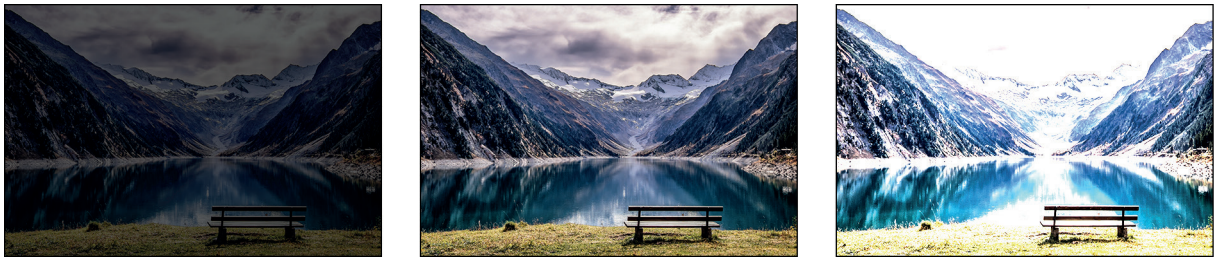

The photographer took the following images using a setting that automatically captures multiple images at different exposures.

What is this setting called? **1**

- ☐ Auto-bracketing
- ☐ Landscape mode
- ☐ Shutter priority
- ☐ White balance

3.

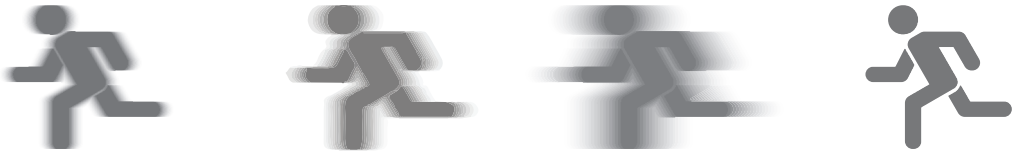

Which of the following best represents a shutter speed of 1/2000 second? **1**

☐ ☐ ☐ ☐

4. A photographer using a DSLR camera in manual mode adds a neutral density filter to their lens.

If the lighting conditions stay the same, which of the following adjustments would ensure that the exposure is unchanged? **1**

- ☐ Select a faster shutter speed
- ☐ Increase the ISO number
- ☐ Close down the aperture
- ☐ Decrease the EV number

MARKS | DO NOT WRITE IN THIS MARGIN

5.

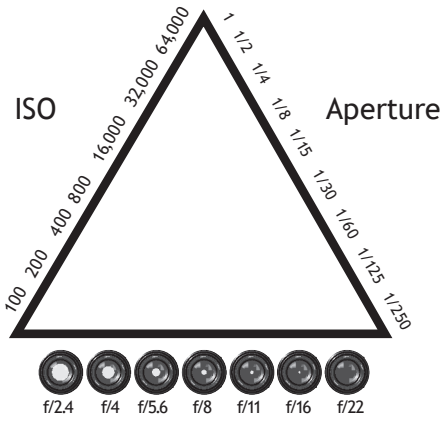

Which diagram correctly illustrates the exposure triangle? **1**

Shutter Speed

☐

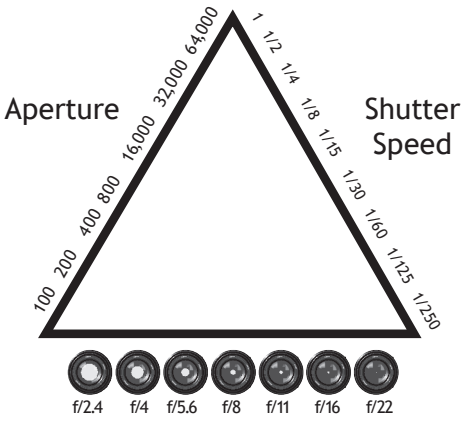

ISO

☐

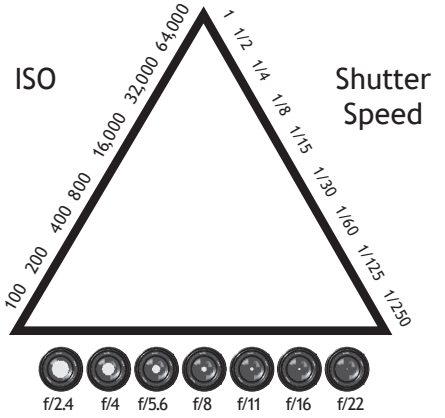

Aperture

☐

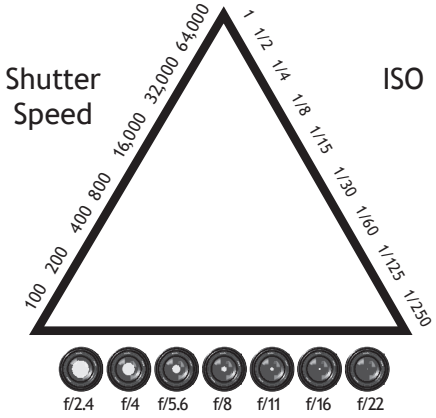

Aperture

☐

6. What information is represented in a histogram? **1**

☐ Tonal range

☐ Digital noise

☐ File size

☐ Colour cast

7.

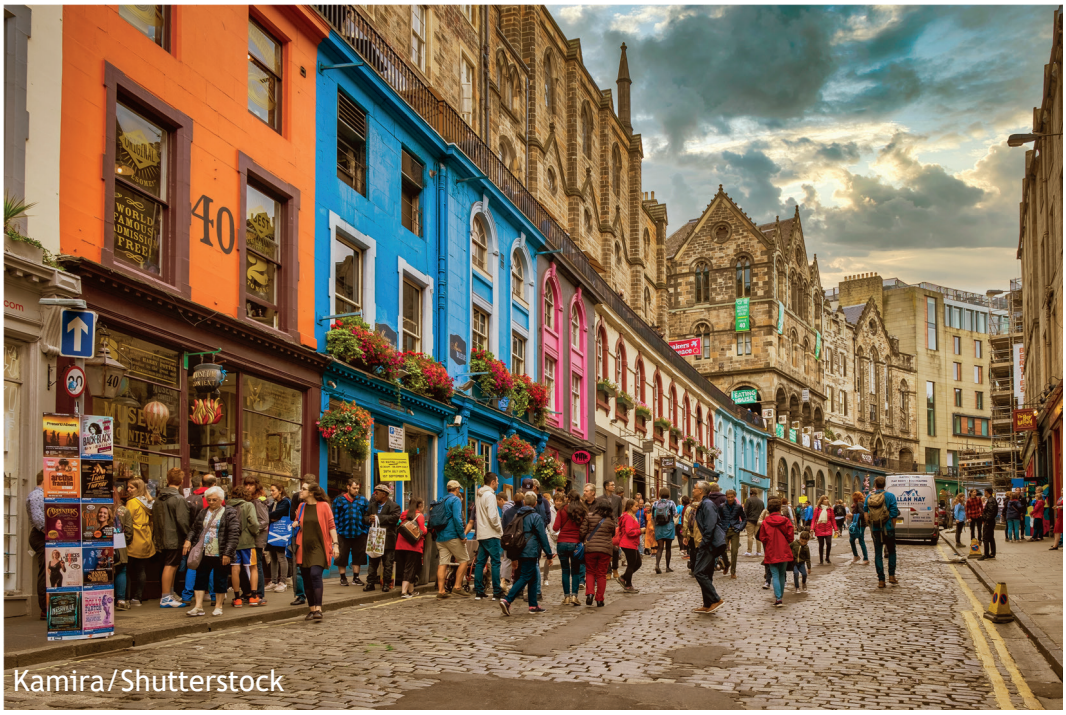

The photographer selected a white balance setting to accurately represent the colours in this scene.

Which white balance setting was used? **1**

- ☐ Fluorescent
- ☐ Sunny
- ☐ Tungsten
- ☐ Cloudy

8. When diffusing incident light, the shadows will be more: **1**

- ☐ Contrasted
- ☐ Softened
- ☐ Polarised
- ☐ Focused

9. A photographer is taking images of a landscape scene with mountains in the distance. They use a specific lens to make the mountains appear closer to the foreground than they actually are.

Which lens would give this effect? **1**

- ☐ Macro
- ☐ Wide angle
- ☐ Telephoto
- ☐ Standard

10. The photographer took image 1, and then changed **one** camera control and applied **one** post-production enhancement to achieve image 2.

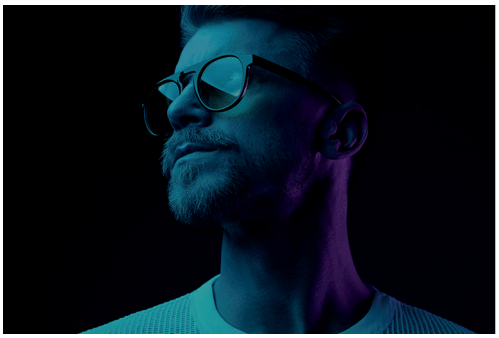

Image 1

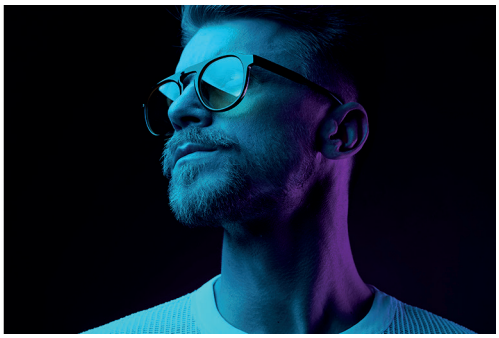

Image 2

Which row in the table shows the **two** changes that the photographer made? **1**

	Camera control	Post-production
☐	Changed to a faster shutter speed	Increased the saturation
☐	Selected a smaller aperture	Adjusted the white balance
☐	Decreased the ISO number	Reduced the brightness
☐	Raised the EV number to +2	Increased the contrast

MARKS | DO NOT WRITE IN THIS MARGIN

SECTION 2 — ANALYSIS — 20 marks

Attempt BOTH questions

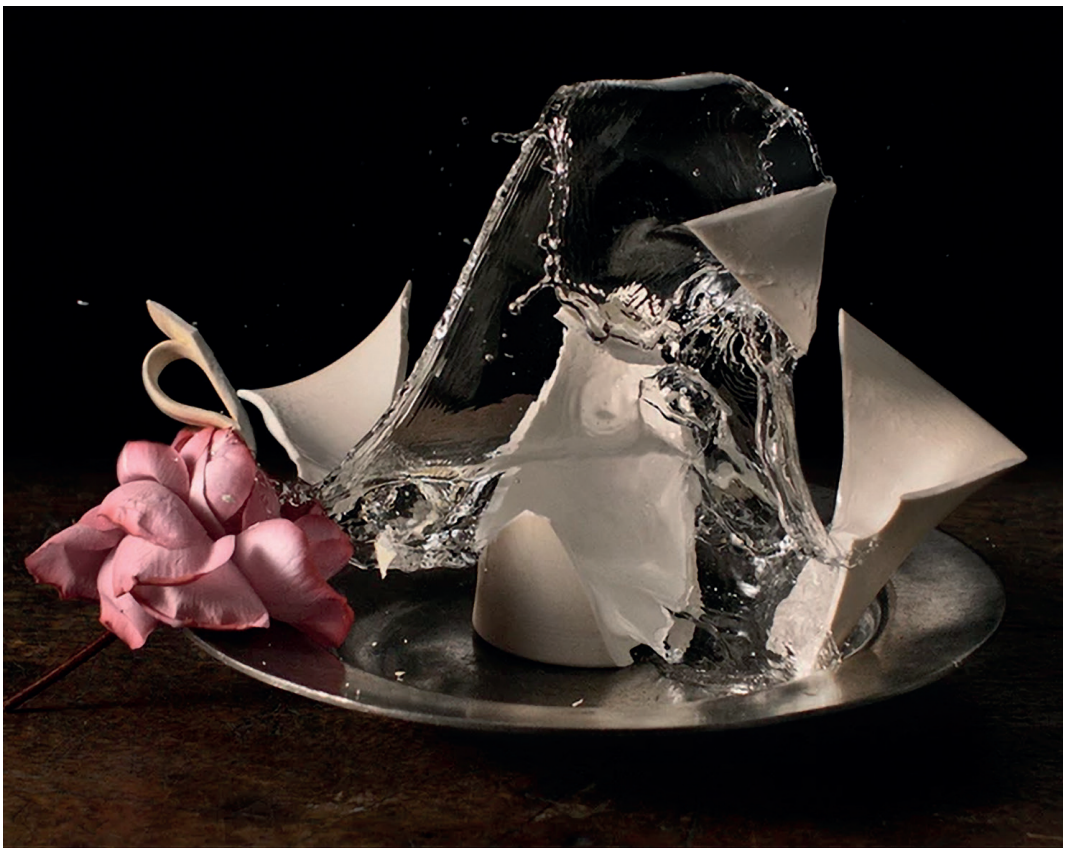

New Orders 01 (2018) by Ori Gersht

Refer to this image on the supplementary sheet when answering question 11.

11. (a) Identify **one** specific camera control the photographer could have used to capture this image.

Explain the effect of the camera control on this image. **2**

Camera control

Explanation

MARKS | DO NOT WRITE IN THIS MARGIN

11. (continued)

(b) Identify **three** pieces of equipment, apart from a camera, which could have been used when taking this image.

Explain the effect of each piece of equipment on this image. **3**

Equipment 1

Explanation

Equipment 2

Explanation

Equipment 3

Explanation

MARKS | DO NOT WRITE IN THIS MARGIN

11. (continued)

(c) Explain how the photographer has used **three** compositional techniques for creative effect in this image. **3**

Compositional technique 1

Explanation

Compositional technique 2

Explanation

Compositional technique 3

Explanation

MARKS | DO NOT WRITE IN THIS MARGIN

11. (continued)

(d) Explain how the photographer has used subject matter to create mood and atmosphere in this image. **2**

MARKS | DO NOT WRITE IN THIS MARGIN

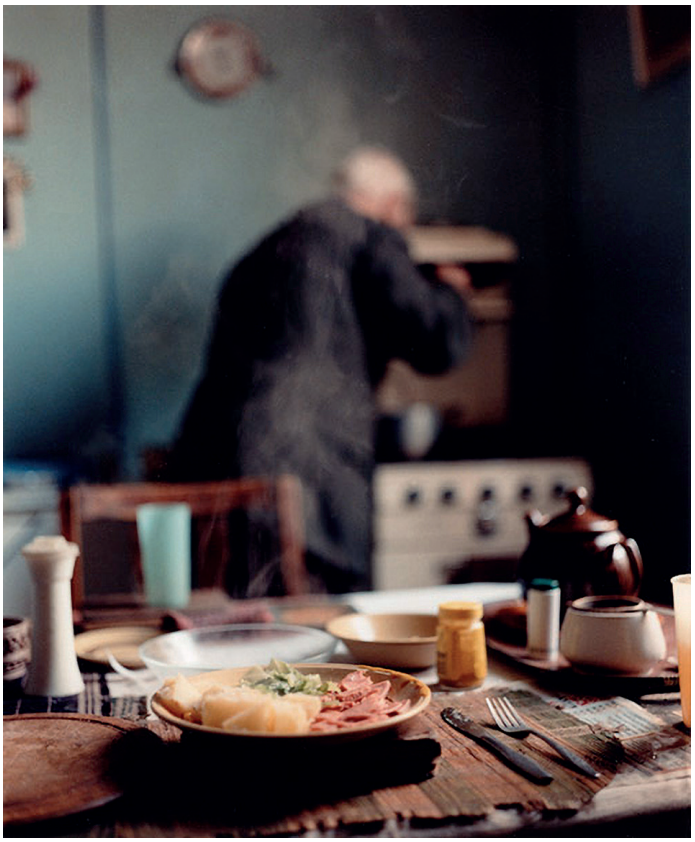

For every minute you are angry you lose sixty seconds of happiness
(2005) by Julian Germain

Refer to this image on the supplementary sheet when answering question 12.

12. Discuss the **technical** and **creative** factors which the photographer would have considered when setting up this shot. **10**

MARKS | DO NOT WRITE IN THIS MARGIN

12. (continued)

MARKS | DO NOT WRITE IN THIS MARGIN

12. (continued)

MARKS | DO NOT WRITE IN THIS MARGIN

12. (continued)

X855760114

MARKS | DO NOT WRITE IN THIS MARGIN

12. (continued)

[END OF QUESTION PAPER]

X855760115

MARKS | DO NOT WRITE IN THIS MARGIN

ADDITIONAL SPACE FOR ANSWERS

X855760116

MARKS | DO NOT WRITE IN THIS MARGIN

ADDITIONAL SPACE FOR ANSWERS

X855760117

[BLANK PAGE]

DO NOT WRITE ON THIS PAGE

[BLANK PAGE]

DO NOT WRITE ON THIS PAGE

X855760119

[BLANK PAGE]

DO NOT WRITE ON THIS PAGE

Acknowledgement of copyright

Question 1	Muhd Imran Ismail/Shutterstock
	Shayne T Wright/Shutterstock.com
	Brian A Jackson/Shutterstock.com
	Golden Dayz/Shutterstock
Question 2	FooTToo/Shutterstock
Question 7	Kamira/Shutterstock.com
Question 10	Jaroslav Monchak/Shutterstock
Question 11	Photograph, "New Orders 01, Untitled 02, 2018" by Ori Gersht. © Ori Gersht. All rights reserved, DACS 2023.
Question 12	Photograph, "For every minute you are angry you lose 60 seconds of happiness" by Julian Germain.

SQA has made every effort to trace the owners of copyright of this item and seek permissions. We are happy to discuss permission requirements and incorporate any missing acknowledgement. Please contact question.papers@sqa.org.uk.

X855760120