National
Qualifications
2022 MODIFIED

X804/76/11 Art and Design

FRIDAY, 27 MAY
9:00 AM – 10:15 AM

Total marks — 30

Attempt EITHER Section 1 OR Section 2

SECTION 1 — EXPRESSIVE ART STUDIES — 30 marks

Attempt Question 1 and TWO other questions from Section 1.

OR

SECTION 2 — DESIGN STUDIES — 30 marks

Attempt Question 7 and TWO other questions from Section 2.

Write your answers clearly in the answer booklet provided. In the answer booklet you must clearly identify the question number you are attempting.

You may use sketches to illustrate your answers.

Use **blue** or **black** ink.

Before leaving the examination room you must give your answer booklet to the Invigilator; if you do not, you may lose all the marks for this paper.

SQA ©

X8047611

MARKS

SECTION 1 — EXPRESSIVE ART STUDIES — 30 marks

Attempt EITHER Section 1 OR Section 2

Attempt this question if you have chosen Section 1.

1. Select **one artwork** you have studied.

With reference to this one artwork, explain the:

- *artist's working methods*
- *artist's choice of subject matter*
- *impact of social, cultural and/or other influences.* **10**

SECTION 1 — EXPRESSIVE ART STUDIES (continued)

Attempt TWO questions from Q2, Q3, Q4, Q5 or Q6 if you have chosen Section 1.

Image for Q2

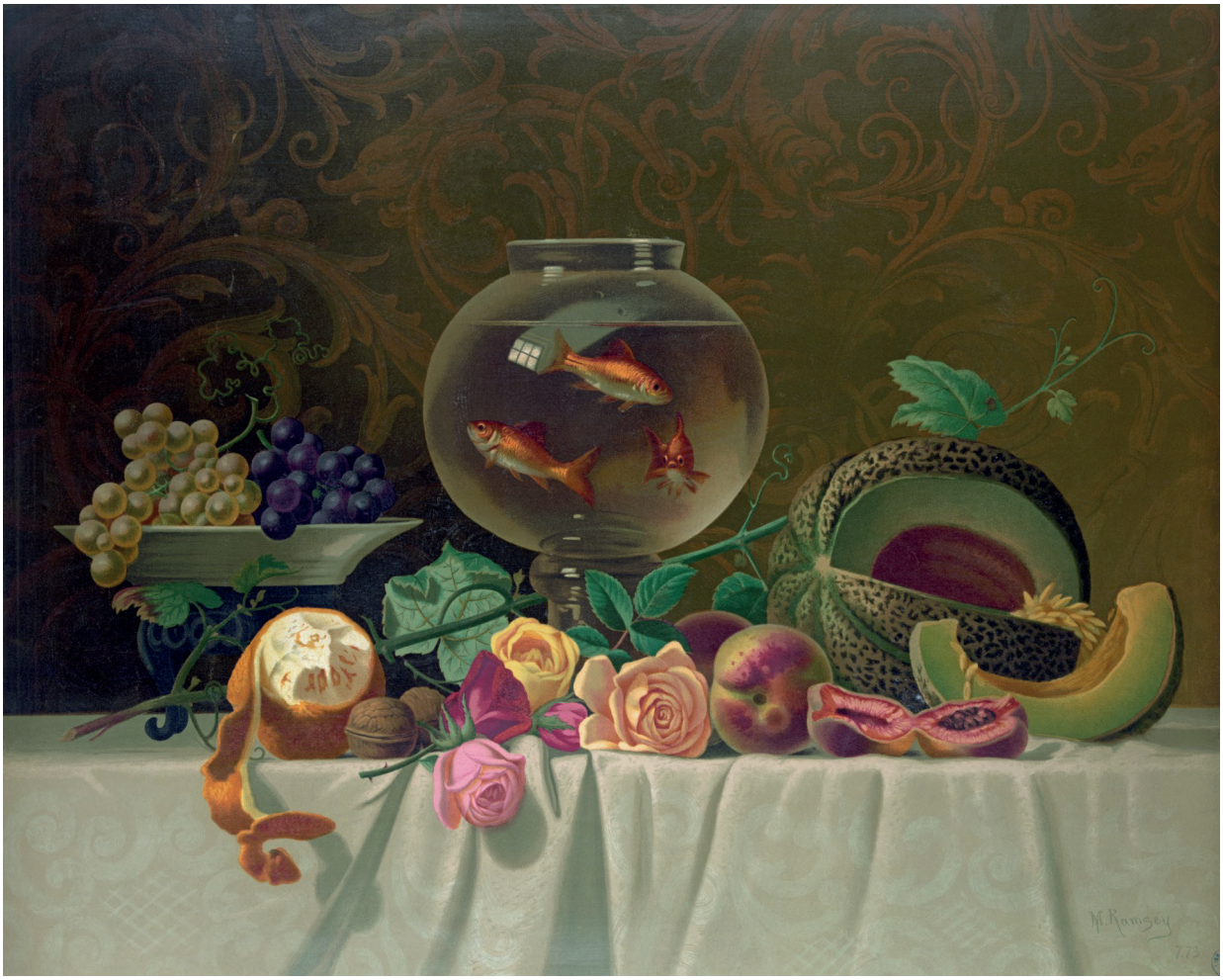

Still Life of Roses, Fruit and a Bowl of Goldfish (1873) by Milne Ramsay
oil on canvas (46 x 77 cm)

2. Analyse the following elements of this painting:

- *composition*
- *subject matter*
- *tone*.

You must fully justify each point you make. **10**

[Turn over

SECTION 1 — EXPRESSIVE ART STUDIES (continued)

Image for Q3

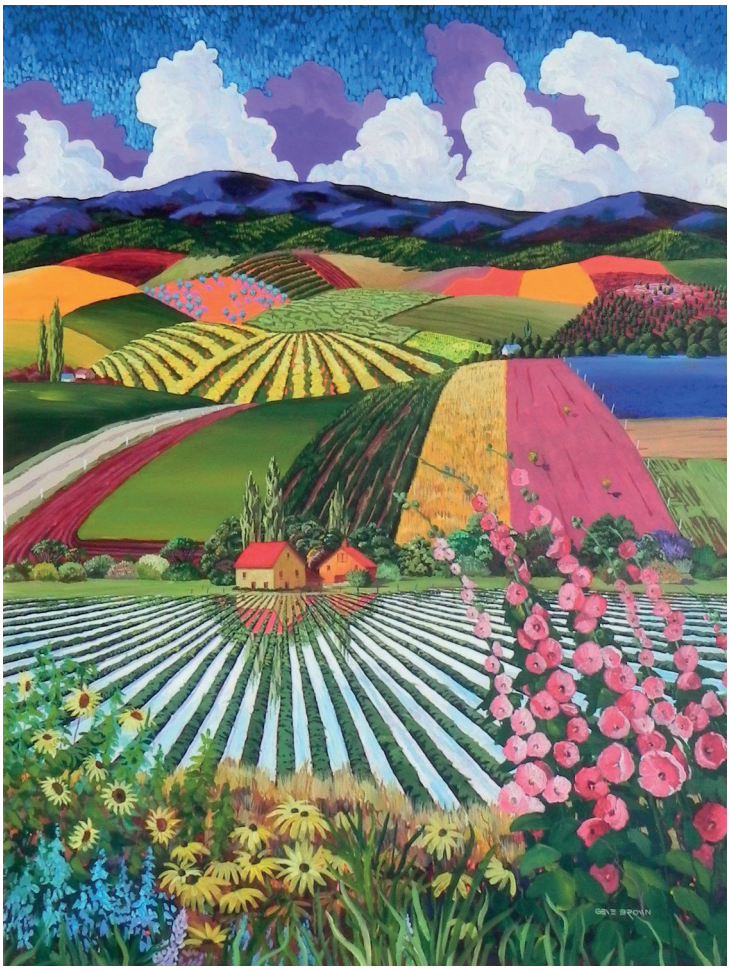

Reflections of Home (2012) by Gene Brown
acrylic on canvas (122 x 91 cm)

3. Analyse the following elements of this painting:

- *colour*
- *pattern*
- *viewpoint*.

You must fully justify each point you make. **10**

SECTION 1 — EXPRESSIVE ART STUDIES (continued)

Images for Q4

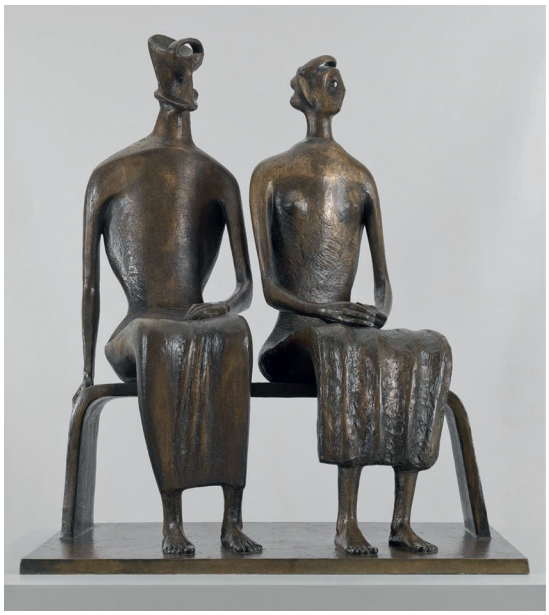

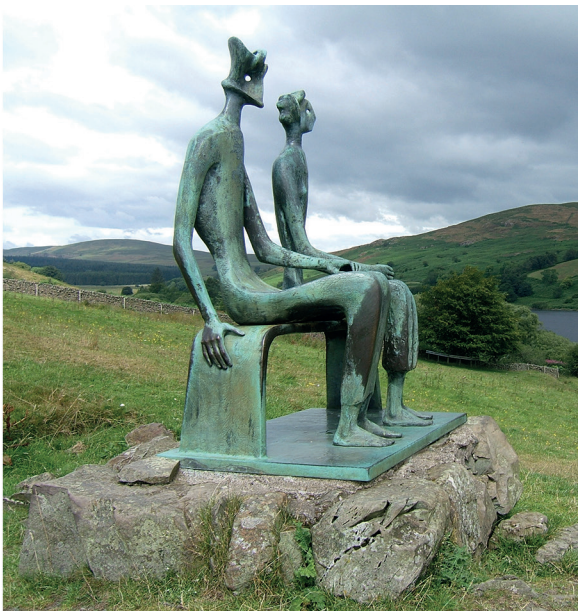

King and Queen (1952–53) by Henry Moore

bronze[1] (164 x 139 x 91 cm)

[1]when bronze is placed outside it changes colour over time

4. Analyse the following elements of this sculpture:

- *form*
- *location*
- *subject matter.*

You must fully justify each point you make. **10**

[Turn over

SECTION 1 — EXPRESSIVE ART STUDIES (continued)

Image for Q5

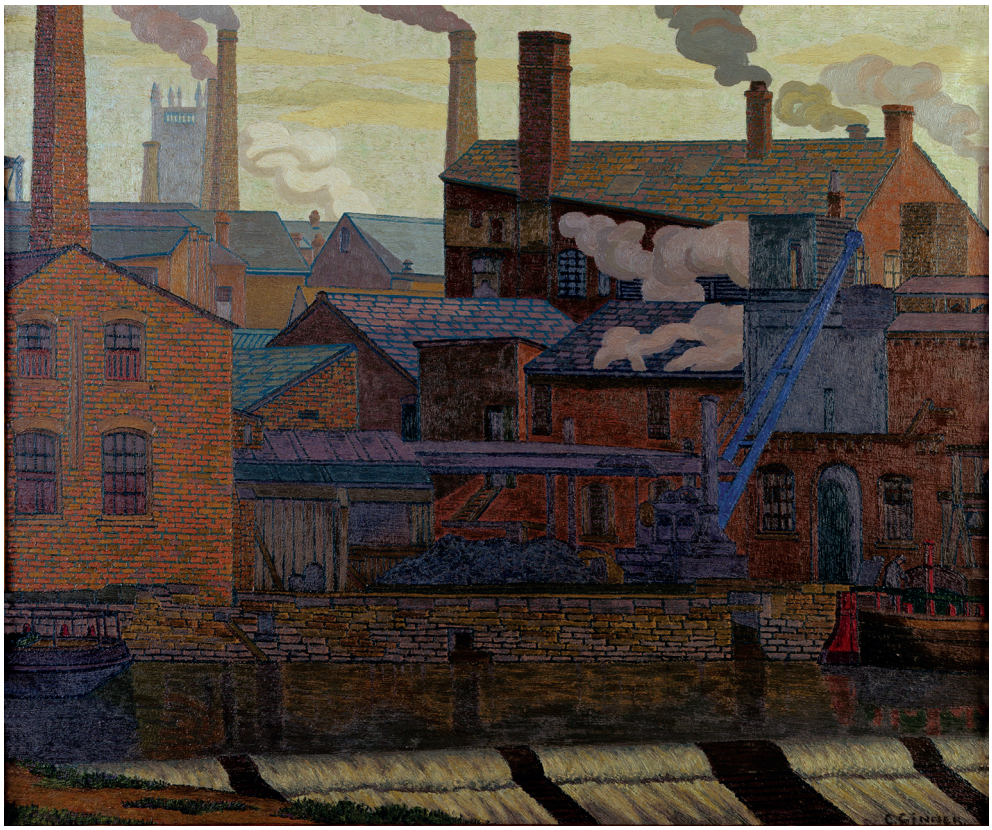

River Aire Leeds Canal (1914) by Charles Ginner
oil on canvas (74 x 58 cm)

5. Analyse the following elements of this painting:

- *colour*
- *mood and atmosphere*
- *shape*.

You must fully justify each point you make. **10**

SECTION 1 — EXPRESSIVE ART STUDIES (continued)

Image for Q6

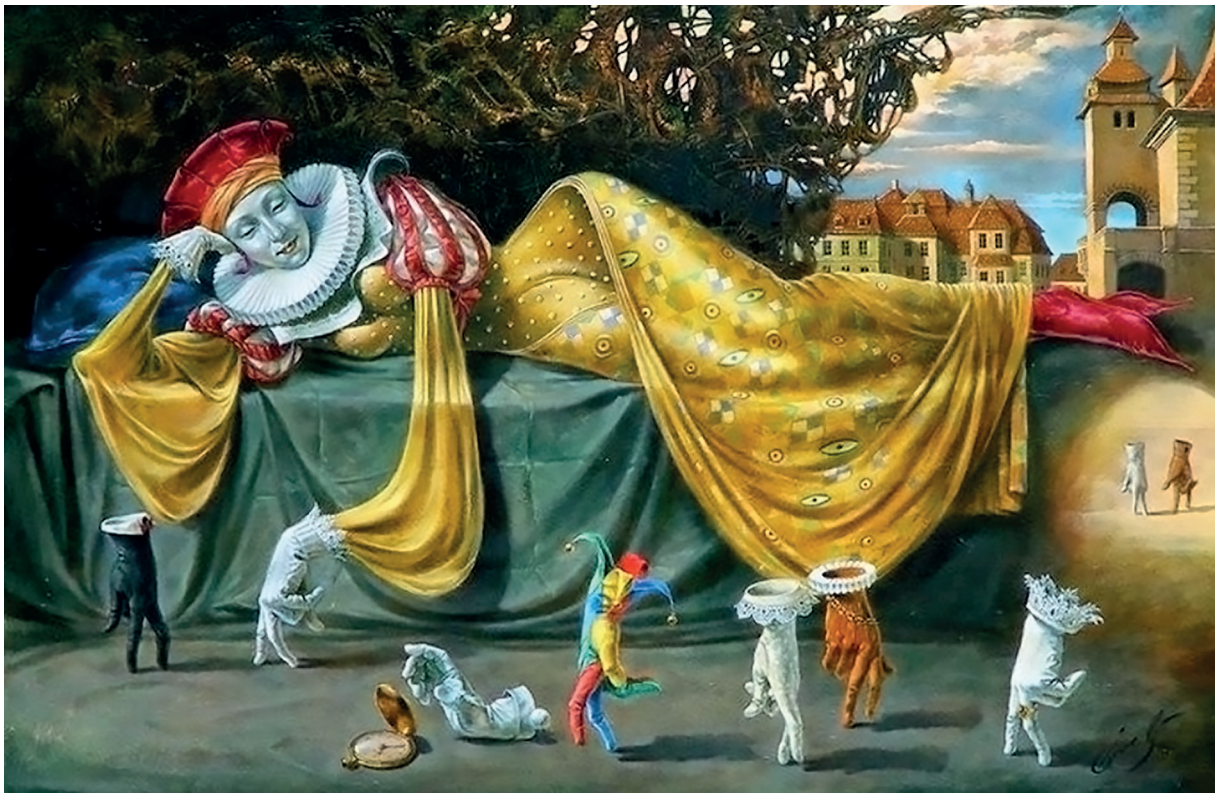

Solitaire of Pantomime (c.2010) by Michael Cheval
oil on canvas (61 x 91 cm)

6. Analyse the following elements of this painting:

- *focal point*
- *style*
- *symbolism*.

You must fully justify each point you make. **10**

[Turn over

MARKS

Do NOT attempt this Section if you have attempted Section 1

SECTION 2 — DESIGN STUDIES — 30 MARKS

Attempt this question if you have chosen Section 2.

7. Select **one design** you have studied.

With reference to this one design, explain the:

- *designer's use of materials and/or technology*
- *designer's use of **one** visual element from line, tone, colour, texture, shape, form, pattern*
- *impact of social, cultural and/or other influences.* **10**

MARKS

Attempt TWO questions from Q8, Q9, Q10, Q11 or Q12 if you have chosen Section 2.

Images for Q8

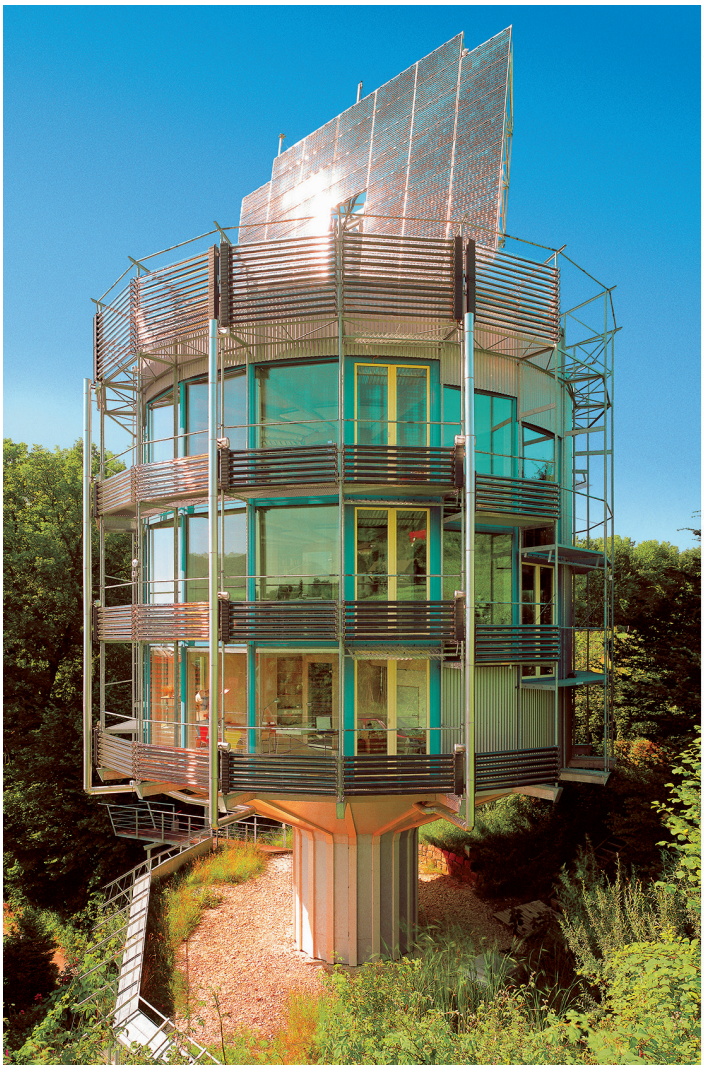

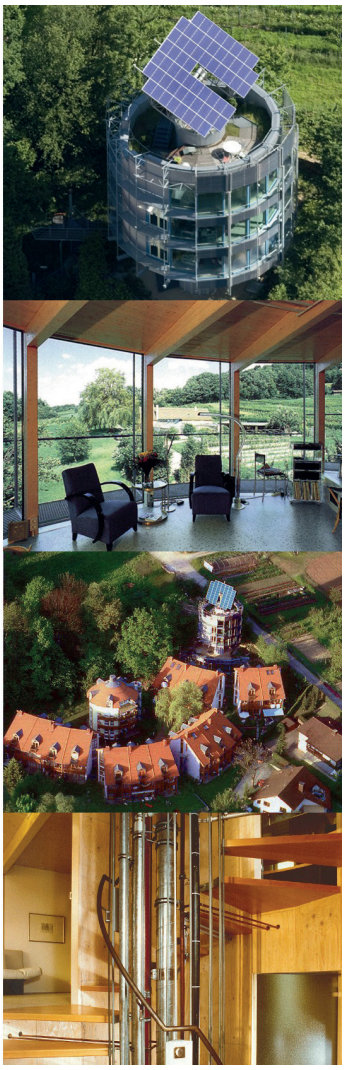

Heliotrope — environmentally friendly rotating house (1994) by Rolf Disch

Materials: solar panels, glass, metal, solar thermal tubing

8. Analyse the following elements of this architectural design:

- *construction*
- *function*
- *target market*.

You must fully justify each point you make. **10**

[Turn over

SECTION 2 — DESIGN STUDIES (continued)

Image for Q9

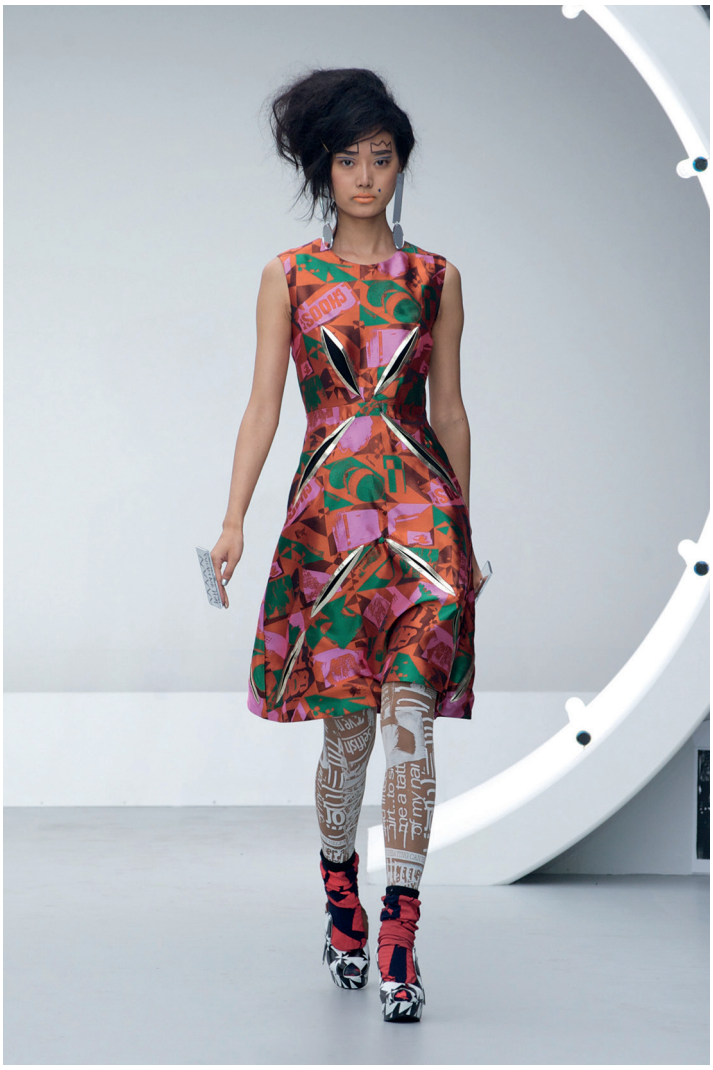

Outfit from the Spring/Summer 2013 Collection by Louise Gray
Materials: screen printed silk, nylon and metallic fabrics

9. Analyse the following elements of this outfit:

- *colour*
- *pattern*
- *target market*.

You must fully justify each point you make. **10**

Images for Q10

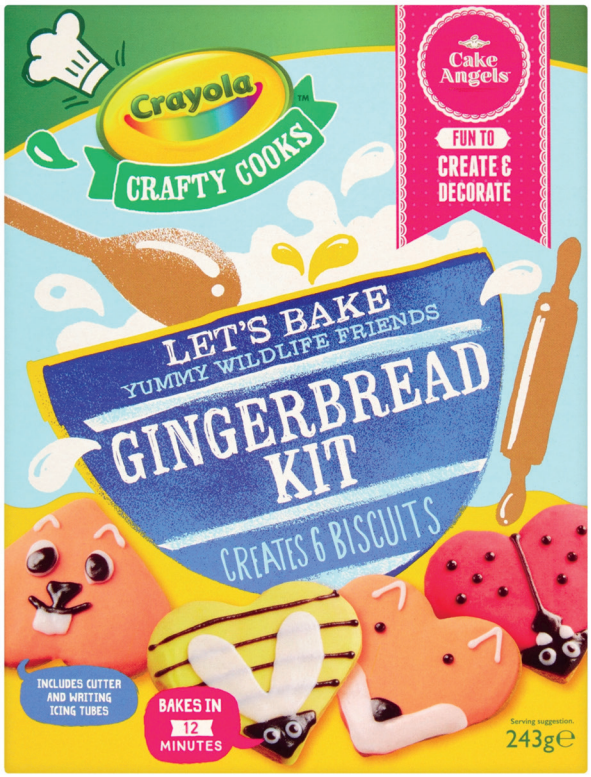

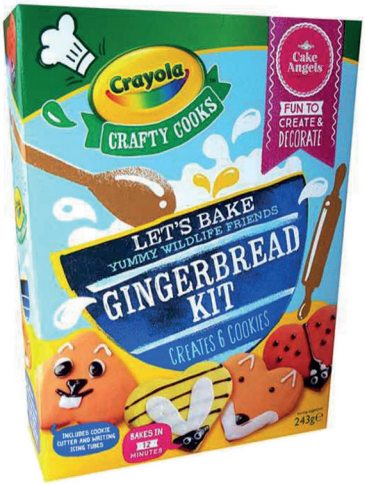

Let's Bake Crayola Gingerbread Kit (2016) by Stocks Taylor Benson Ltd
printed graphic design for packaging

10. Analyse the following elements of this graphic design:

- *imagery*
- *layout*
- *typography.*

You must fully justify each point you make. **10**

[Turn over

MARKS

Image for Q11

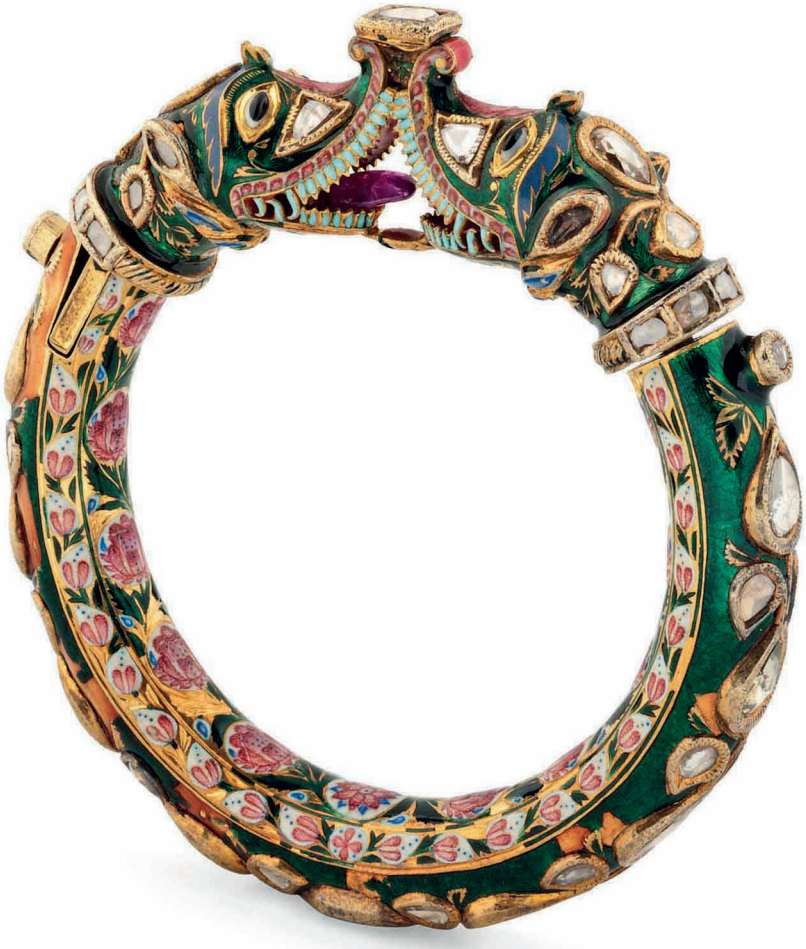

North Indian bracelet 19th century, unknown designer
Materials: gold, diamonds and enamel
9 cm diameter
removable pin opening at the top

11. Analyse the following elements of this bracelet design:

- *decoration*
- *materials*
- *wearability.*

You must fully justify each point you make. **10**

SECTION 2 — DESIGN STUDIES (continued)

Images for Q12

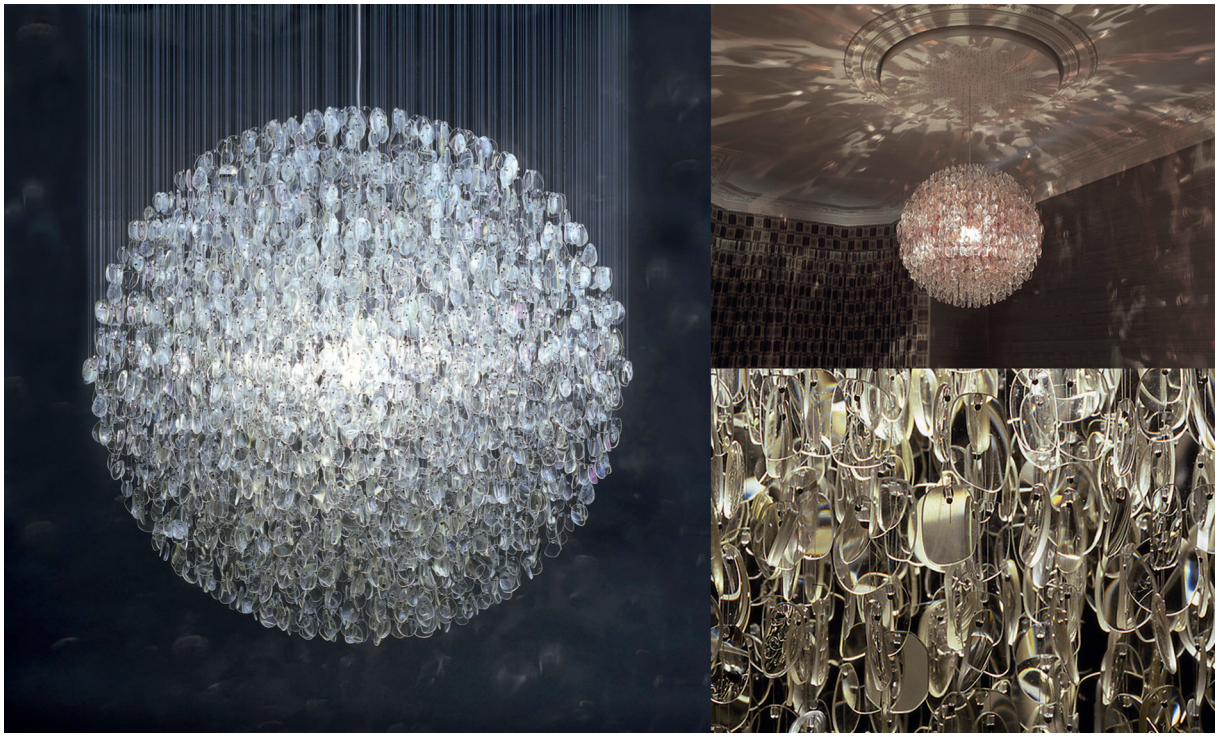

Optical — chandelier (2007) by Stuart Haygarth

Materials: 4500 clear spectacle lenses removed from used frames, MDF[1] ceiling platform, micro cable

(diameter — 1.5 m)

[1]MDF — a strong dense engineered wood

12. Analyse the following elements of this lighting design:

- *aesthetics*
- *materials*
- *scale*.

You must fully justify each point you make. **10**

[END OF QUESTION PAPER]

[BLANK PAGE]

DO NOT WRITE ON THIS PAGE

[BLANK PAGE]

DO NOT WRITE ON THIS PAGE

[BLANK PAGE]

DO NOT WRITE ON THIS PAGE

Acknowledgement of copyright

Section 1 Question 2	Painting, "Still Life of Roses, Fruit and a Bowl of Goldfish" by Milne Ramsay. Public Domain.
Section 1 Question 3	Painting, "Reflections of Home" by Gene Brown. SQA has made every effort to trace the owners of copyright of this item and seek permissions. We are happy to discuss permission requirements and incorporate any missing acknowledgement. Please contact question.papers@sqa.org.uk.
Section 1 Question 4	(Photograph on left) Photograph of sculpture of "King and Queen" by Henry Moore. Reproduced by permission of Tate Images. Photo: © Tate.
Section 1 Question 4	(Photograph on right) Photograph by Kevin Mayne of sculpture of "King and Queen." Reproduced by kind permission of Kevin Mayne.
Section 1 Question 5	Painting, "River Aire Leeds Canal" by Charles Ginner. Public Domain.
Section 1 Question 6	Painting, "Solitaire of Pantomime" by Michael Cheval. SQA has made every effort to trace the owners of copyright of this item and seek permissions. We are happy to discuss permission requirements and incorporate any missing acknowledgement. Please contact question.papers@sqa.org.uk.
Section 2 Question 8	Five images of "Heliotrope" designed by Rolf Disch, are taken from www.rolfdisch.de. Reproduced by kind permission of Rolf Disch Solar Architektur.
Section 2 Question 9	Image of "Outfit from Spring/Summer 2013 Collection" by Louise Gray. SQA has made every effort to trace the owners of copyright of this item and seek permissions. We are happy to discuss permission requirements and incorporate any missing acknowledgement. Please contact question.papers@sqa.org.uk.
Section 2 Question 10	Two images of "Let's Bake Crayola Gingerbread Kit" by Cake Angels. SQA has made every effort to trace the owners of copyright of this item and seek permissions. We are happy to discuss permission requirements and incorporate any missing acknowledgement. Please contact question.papers@sqa.org.uk.
Section 2 Question 11	Image of "North Indian Bracelet, 19th Century." Private Collection Photo © Christie's Images/Bridgeman Images.
Section 2 Question 12	Three images of "Optical Chandelier" by Stuart Haygarth are reproduced by permission of Stuart Haygarth.