FOR OFFICIAL USE

National
Qualifications
2021 ASSESSMENT RESOURCE

Mark

X807/77/01

Biology
Section 1 — Answer grid and Section 2

Duration — 3 hours

X807770 1

Fill in these boxes and read what is printed below.

Full name of centre

Town

Forename(s)

Surname

Number of seat

Date of birth

Day

Month

Year

Scottish candidate number

Total marks — 100

SECTION 1 — 20 marks

Attempt ALL questions.

Instructions for the completion of Section 1 are given on *page 02*.

SECTION 2 — 80 marks

Attempt ALL questions.

A supplementary sheet for question 1 is enclosed inside the front cover of this question paper.

Write your answers clearly in the spaces provided in this booklet. Additional space for answers and rough work is provided at the end of this booklet. If you use this space you must clearly identify the question number you are attempting. Any rough work must be written in this booklet. Score through your rough work when you have written your final copy.

Use **blue** or **black** ink.

Before leaving the examination room you must give this booklet to the Invigilator; if you do not, you may lose all the marks for this paper.

SQA ©

X807770101

SECTION 1 — 20 marks

The questions for Section 1 are contained in the question paper X807/77/02.

Read these and record your answers on the answer grid on *page 03* opposite.

Use **blue** or **black** ink. Do NOT use gel pens or pencil.

1. The answer to each question is **either** A, B, C or D. Decide what your answer is, then fill in the appropriate bubble (see sample question below).

2. There is **only one correct** answer to each question.

3. Any rough working should be done on the additional space for answers and rough work at the end of this booklet.

Sample question

The thigh bone is called the

A humerus

B femur

C tibia

D fibula.

The correct answer is **B** — femur. The answer **B** bubble has been clearly filled in (see below).

A	B	C	D
○	●	○	○

Changing an answer

If you decide to change your answer, cancel your first answer by putting a cross through it (see below) and fill in the answer you want. The answer below has been changed to **D**.

A	B	C	D
○	~~●~~	○	●

If you then decide to change back to an answer you have already scored out, put a tick (✓) to the **right** of the answer you want, as shown below:

A	B	C	D
○	~~●~~✓	○	~~●~~

or

A	B	C	D
○	~~●~~✓	○	○

SECTION 1 — Answer grid

0BJ20AD1

	A	B	C	D
1	○	○	○	○
2	○	○	○	○
3	○	○	○	○
4	○	○	○	○
5	○	○	○	○
6	○	○	○	○
7	○	○	○	○
8	○	○	○	○
9	○	○	○	○
10	○	○	○	○
11	○	○	○	○
12	○	○	○	○
13	○	○	○	○
14	○	○	○	○
15	○	○	○	○
16	○	○	○	○
17	○	○	○	○
18	○	○	○	○
19	○	○	○	○
20	○	○	○	○

X807770103

[BLANK PAGE]

DO NOT WRITE ON THIS PAGE

X807770104

[Turn over for next question

DO NOT WRITE ON THIS PAGE

MARKS | DO NOT WRITE IN THIS MARGIN

SECTION 2 — 80 marks

Attempt ALL questions

Question 12 contains a choice

1. Read through the supplementary sheet for question 1 before attempting this question.

(a) Refer to **Figure 1**.

Describe **two** differences between the patterns of pulses in the 'long chirp' and 'short chirp' sections of the song. **2**

(b) Refer to **Figure 2**.

Explain why, for male crickets, 60% would be the optimum percentage of long chirp to produce from those tested. **2**

(c) Males are likely to produce less cricket song when their immune systems are challenged by parasite infection.

(i) Explain why parasitised males produce less song. **1**

(ii) Suggest how females may benefit from this behaviour. **1**

MARKS | DO NOT WRITE IN THIS MARGIN

1. (continued)

(d) The crickets and the female parasitoid flies show convergent evolution of hearing apparatus.

Explain what is meant by convergent evolution. **1**

(e) Refer to **Figure 3**.

(i) Give one general conclusion about the responses shown by flatwing males compared to normal males. **1**

(ii) Considering these results and the researchers' hypothesis, explain the rapid evolution of the cricket population on Kauai. **2**

[Turn over

MARKS | DO NOT WRITE IN THIS MARGIN

2.

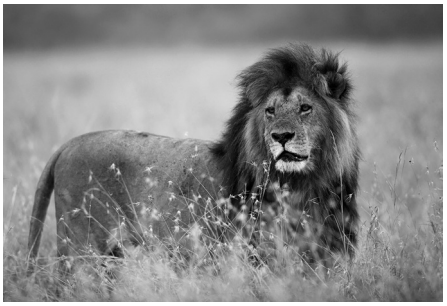

In lions the colour of the mane is an important indicator of reproductive success. Only male lions have manes, and the growth and depth of colour of their mane is influenced by testosterone levels.

(a) During testosterone signalling, testosterone enters the cell and binds to its receptor in the cytosol to form a hormone-receptor complex.

(i) What property of the testosterone molecule allows it to pass directly through the membrane? **1**

_____

(ii) Describe how this hormone-receptor complex produces a cellular response. **2**

_____

_____

_____

(iii) Testosterone influences both mane colour and length. These traits are controlled by different genes.

Explain how a single signalling molecule such as testosterone is able to influence the expression of multiple genes. **1**

_____

_____

MARKS | DO NOT WRITE IN THIS MARGIN

2. (continued)

(b) Hormones such as insulin do not enter the cell and yet influence multiple cellular pathways in a cell.

Describe how insulin is able to activate intracellular signalling pathways. **2**

[Turn over

MARKS | DO NOT WRITE IN THIS MARGIN

3. The study of specific proteins often requires purification of the protein from the entire mixture of proteins present in tissue or cells. The table gives data from steps in the purification of an enzyme.

Step	Total protein (milligrams)	Total enzyme activity (units)	Specific activity of enzyme (units per milligram)	Yield of enzyme (%)
Tissue extract	15 000	150 000	10	100
Purification stage 1	4500	121 500		81
Purification stage 2	150	75 000	500	50
Purification stage 3	7	63 000	9000	

(a) Complete the table by inserting the following values.

(i) The specific activity of the enzyme after purification stage 1. **1**

Space for calculation

(ii) The yield of enzyme after purification stage 3. **1**

Space for calculation

MARKS | DO NOT WRITE IN THIS MARGIN

3. (continued)

(b) SDS polyacrylamide gel electrophoresis (SDS-PAGE) was used to estimate the number of proteins present after each step.

(i) Describe how SDS-PAGE is used to separate proteins. **2**

_____

_____

_____

_____

(ii) SDS-PAGE following purification stage 3 showed the presence of three different proteins.

These were transferred onto a solid medium, and an antibody linked to a reporter enzyme was used to identify the enzyme being purified.

Name the technique described. **1**

_____

[Turn over

MARKS | DO NOT WRITE IN THIS MARGIN

4. Glucose transport into cells is an essential process within all multicellular organisms. This happens via transport proteins embedded in the plasma membrane and is either a passive or an active process.

(a) Where there is a higher glucose concentration outside the cell, glucose molecules enter via passive transport. This is the case for fat and muscle cells.

Name the glucose transporter that enables glucose transport in these cells. **1**

_____

(b)

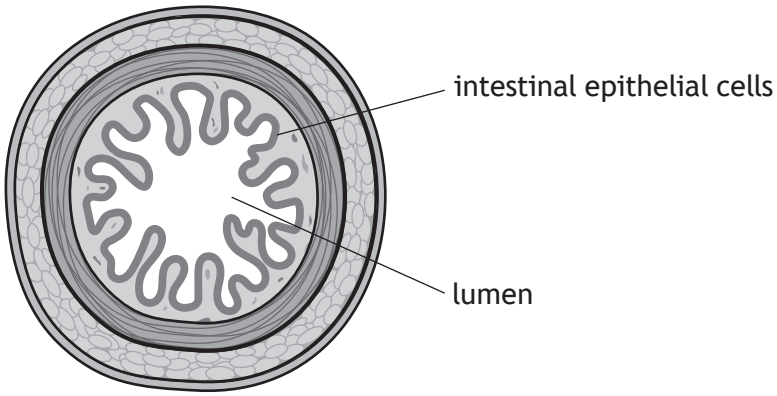

The diagram shows a cross-section of the small intestine in a mammal.

(i) In the small intestine the concentration of glucose in the lumen may be lower than the concentration of glucose within the cells lining it. Glucose is therefore transported into the intestinal epithelial cells against its concentration gradient.

Describe the mechanism of glucose symport. **3**

_____

_____

_____

_____

_____

_____

MARKS | DO NOT WRITE IN THIS MARGIN

4. (b) (continued)

(ii) Greenfly are insects that feed on the sugar-rich sap of plants. It has been found that the cells lining the gut of greenfly do not carry out glucose symport. These invertebrates can still successfully transport sugar into the cells lining their gut.

Suggest an explanation for this observation. **2**

_____

_____

_____

[Turn over

MARKS | DO NOT WRITE IN THIS MARGIN

5. Describe the pathway by which proteins translated on the rough endoplasmic reticulum (RER) are modified and then secreted from the cell. **5**

[Turn over for next question

DO NOT WRITE ON THIS PAGE

MARKS | DO NOT WRITE IN THIS MARGIN

6. In an investigation, samples of normal and tumour cells were examined and their cell cycle phase determined under the microscope.

The results are shown in the table.

	Number of cells in phase	
Phase	**Normal cells**	**Tumour cells**
Interphase	920	48
Prophase	79	16
Metaphase	86	30
Anaphase	10	15
Telophase	55	11

(a) (i) The mitotic index (MI) is the percentage of cells in a sample that are undergoing mitosis.

Calculate the MI for the **tumour** cells. **1**

Space for calculation

_____%

(ii) Give a feature of metaphase cells that would allow them to be identified under the microscope. **1**

_____

(iii) There could be concern over the reliability of the data due to the small sample size, which might result in a non-representative sample.

Give one feature of a representative sample. **1**

_____

_____

MARKS | DO NOT WRITE IN THIS MARGIN

6. (continued)

(b) Further investigation of the tumour cells revealed that they had a mutated version of the gene coding for the retinoblastoma protein, resulting in failure of the G1 checkpoint.

(i) Describe the role of cyclins in cell cycle progression. **1**

_____

(ii) Explain how the mutation in these tumour cells leads to loss of cell cycle control. **2**

_____

_____

_____

(iii) Underline one of the alternatives in each pair of brackets to make the following sentences correct. **1**

Failure of the G1 checkpoint in these cells will result in them

taking {more / less} time to progress through the cell cycle due to

spending {more / less} time in cell cycle arrest.

[Turn over

MARKS | DO NOT WRITE IN THIS MARGIN

7. Peregrine falcons, *Falco peregrinus*, are birds of prey. As a result of persecution by humans and the effects of pesticides in the food chain, their numbers decreased to a low-point in the 1960s. Conservation measures have helped the recovery of this species, and their numbers are monitored by surveys.

The table gives data comparing results from a 2014 survey with data collected in 2002.

Area	Number of breeding pairs of peregrine falcons	
	2002	**2014**
Wales	283	249
Scotland	571	509
England	470	628
Isle of Man	31	23
Northern Ireland	82	96
Total	1437	1505

In 2014 two survey techniques were used to collect information about peregrine falcon numbers: 'random-square' surveys and 'site-based' surveys. For the random-square survey, volunteers randomly selected 5 km × 5 km squares within the peregrine falcons' range. Each square was searched for suitable habitats and the presence of peregrine falcons. More than 2000 squares, representing more than 20% of the land area, were surveyed in this way. The site-based survey involved visiting and counting peregrine falcons at all known nesting sites.

(a) Suggest why the use of the random-square survey technique would improve the accuracy of the data collected compared to site-based surveying alone. **1**

(b) The data show that, overall, peregrine falcon numbers in the UK have increased between 2002 and 2014.

Give one other **general** conclusion that can be drawn from the data. **1**

MARKS | DO NOT WRITE IN THIS MARGIN

7. (continued)

(c) Birds of prey remain under threat from illegal human activities, such as interference with their nesting sites.

(i) It has been suggested that the persecution of peregrine falcons may be greater in some areas.

How could the data be used to support this suggestion? **1**

_____

_____

(ii) Suggest one way in which individual birds could be monitored. **1**

_____

(d) The RSPB organise an annual Big Garden Birdwatch, which is carried out by approximately 500 000 people over three days. Participants are asked to observe their gardens for 1 hour from a fixed location. The numbers and species of birds observed are recorded and submitted to the RSPB for analysis.

(i) State the term used to describe sampling that records all individuals from a fixed location. **1**

_____

(ii) Suggest one way in which validity may be compromised in this procedure. **1**

_____

_____

[Turn over

MARKS | DO NOT WRITE IN THIS MARGIN

8.

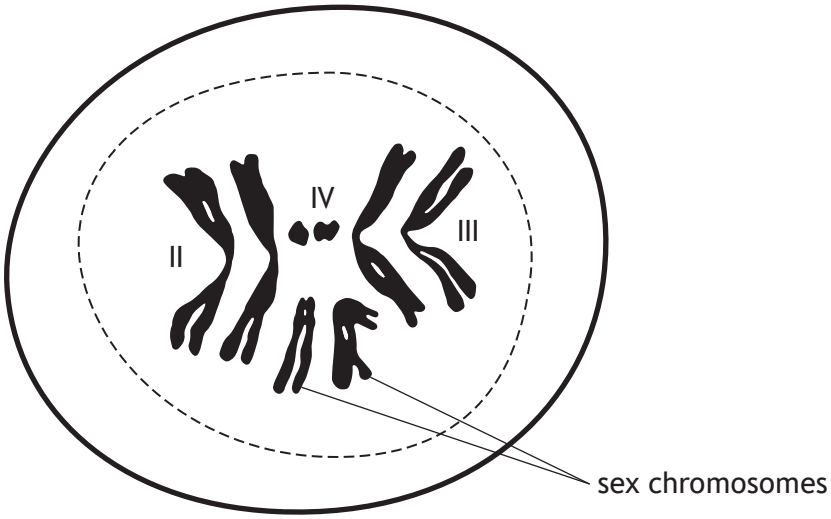

The diagram shows an early stage of meiosis in a cell from a male fruit fly.

(a) Chromosome pairs II, III and IV are homologous and have the same size and shape.

State one other feature shared by homologous chromosomes. **1**

_____

(b) What is the haploid chromosome number for this species? **1**

_____

(c)

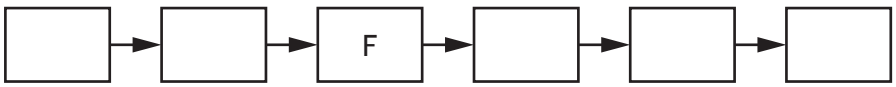

Prior to meiosis I the chromosomes replicate to form two chromatids.

The following statements describe some of the stages in meiosis I.

A. Cytokinesis occurs
B. Pairing of homologous chromosomes
C. Chromosomes attach to spindle
D. Chromosomes of each homologous pair separate
E. Chromosomes condense
F. Chiasmata formation takes place

Place these stages in the correct sequence in the boxes below. **1**

MARKS | DO NOT WRITE IN THIS MARGIN

8. (continued)

(d) Describe chiasmata and explain their significance in meiosis. **3**

[Turn over

9.

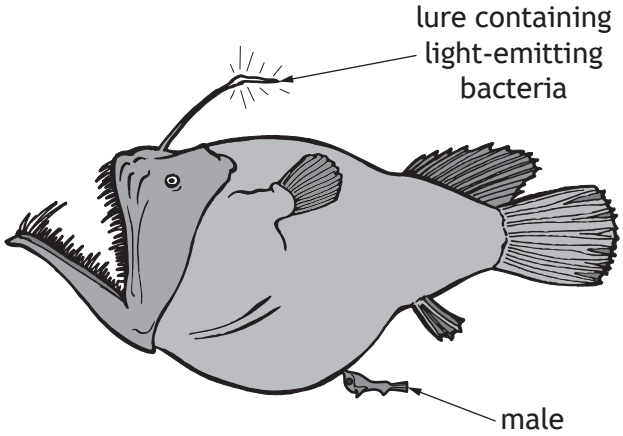

The triplewart seadevil, *Cryptopsaras couesii*, is a deep sea anglerfish. Males are much smaller than females and have a digestive system that has stunted growth. The males lack jaws strong enough to catch prey.

When first captured by scientists, the female fish appeared to have parasites attached to them, which turned out to be very small male fish. Finding a mate is problematic as encounters are rare. When a male does find a female, he bites into her skin and releases an enzyme that digests the skin of his mouth and her body, fusing the pair down to blood vessel level. This attached male is then available to fertilise eggs when the female releases them.

(a) In many species males are larger and more conspicuous than females.

State the term that describes the size difference in this anglerfish species where the females are larger than the males. **1**

_____

(b) (i) Suggest why the male fish in this example might have been considered parasitic. **1**

_____

_____

(ii) Give one reason why this relationship is **not** parasitic. **1**

_____

_____

MARKS | DO NOT WRITE IN THIS MARGIN

9. (continued)

(c) Deep sea anglerfish live in total darkness, over 1000 m below sea level. They possess a glowing lure that attracts prey as well as mates. The light from inside the lure is made by light-emitting bacteria that live in extracellular skin grooves of the fish lure. The light-emitting lure bacteria have lost most of the genes associated with making amino acids and breaking down nutrients.

(i) Explain why the relationship between the lure bacteria and the deep sea anglerfish may be described as mutualistic. **2**

_____

_____

_____

(ii) The light-emitting bacteria have retained genes to make a flagellum for moving in water.

Suggest the benefit to the bacteria of retaining these genes. **1**

_____

_____

(iii) Changes in the traits of the anglerfish act as selection pressures on the light-emitting bacteria and vice versa.

Name this process. **1**

_____

[Turn over

DO NOT WRITE IN THIS MARGIN

10.

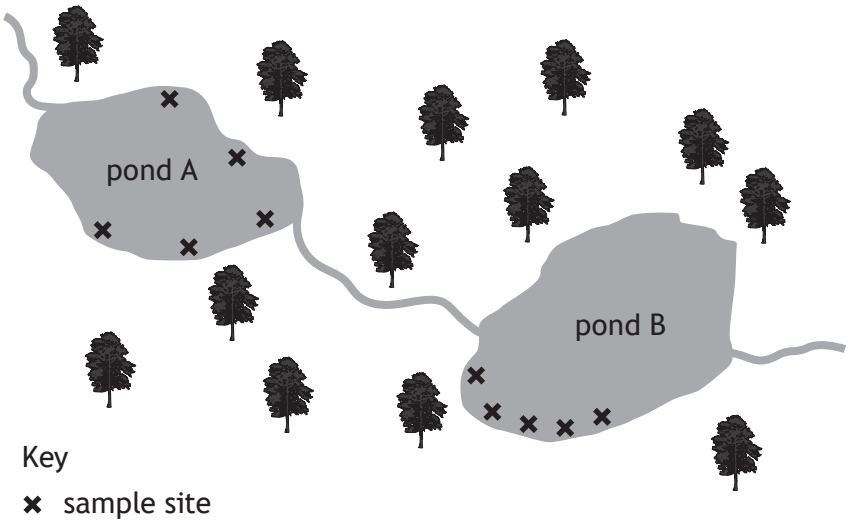

A student investigated the effects of pond water pH on the growth of algal populations. They took five separate 250 cm^3 samples of pond water, from each of two different ponds near to each other in a forest. Water temperature and pH were measured at each sample site. Sample sites were decided by where the student could access the ponds safely.

In the laboratory, the student used a colorimeter to measure the percentage transmission of light through small volumes of the pond water samples.

Results from this investigation are shown in the table.

Sample		pH	Temperature (°C)	% Transmission
Pond A	1	6·7	8	25
	2	6·5	8	25
	3	5·6	7	65
	4	7·1	8	22
	5	6·9	7	45
	Mean	6·6	8	36
Pond B	1	5·8	8	15
	2	6·1	7	29
	3	6·2	8	20
	4	5·9	8	69
	5	6·9	7	21
	Mean	6·2	8	

10. (continued)

MARKS | DO NOT WRITE IN THIS MARGIN

(a) Complete the mean percentage transmission value in the table for Pond B. **1**

Space for calculation

(b) Suggest a null hypothesis for this investigation. **1**

(c) Suggest an appropriate blank for the calibration of the colorimeter in this investigation. **1**

(d) Explain why the temperature of the pond water was measured as well as the pH levels. **1**

(e) Explain why it was not possible to carry out a negative control in this investigation. **1**

(f) Suggest how the precision of the colorimeter readings could be determined. **1**

(g) The student concluded that algae grow best in pond water with a lower pH.

Suggest a reason why their conclusion may **not** be valid. **1**

[BLANK PAGE]

DO NOT WRITE ON THIS PAGE

MARKS | DO NOT WRITE IN THIS MARGIN

11.

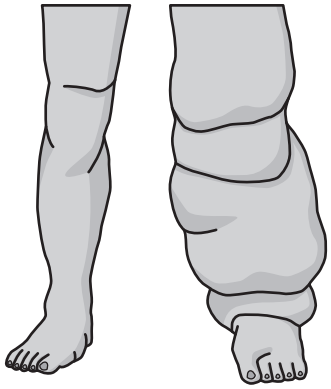

Lymphatic filariasis is a human disease caused by infection with the parasitic nematode worm *Wuchereria bancrofti*. Adult worms live in the lymphatic vessels and disrupt the normal fluid drainage function of this system. Blockage of the lymphatic system can lead to swelling of limbs. Adult worms can live for approximately 6–8 years and, during their lifetime, produce millions of microfilariae (immature larvae) that circulate around the body in the blood.

(a) What term is used to describe the harm caused by a parasite to its host species? **1**

_____

(b) Humans are the definitive host for *Wuchereria bancrofti*.

Describe what is meant by a definitive host. **1**

_____

_____

[Turn over

DO NOT WRITE IN THIS MARGIN

11. (continued)

Two drugs, Ivermectin and DEC, were compared in a field trial to treat *Wuchereria bancrofti* infections. The trial was double-blind and placebo-controlled. Thirty infected men were randomly assigned one of three treatments: one single dose of Ivermectin; DEC daily for eight days; a placebo. Both drugs quickly reduced microfilaria counts in samples of skin tissue.

The results are shown in **Figure 1**.

Figure 1

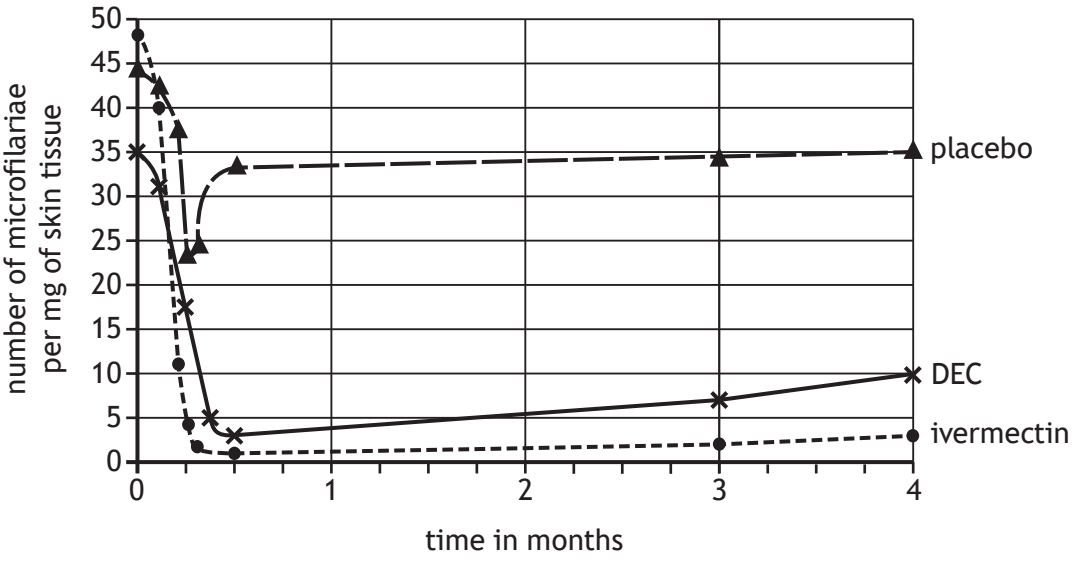

Figure 2 shows the results of an analysis of adult worms in lymph tissue samples taken two months after treatment.

Figure 2

		Total number of adult worms found in lymph tissue samples taken two months after treatment		
Characteristics of worms		**Ivermectin**	**DEC**	**Placebo**
Male	**Alive**	37	43	59
	Dead	1	1	0
Female	**Alive**	82	91	101
	Dead	3	4	10

MARKS | DO NOT WRITE IN THIS MARGIN

11. (continued)

(c) Refer to **Figure 1**.

Calculate the total number of microfilariae in the skin of a placebo-treated 75 kg male after 4 months, assuming that his skin is 16% of total body mass. **2**

Space for calculation

(d) Give one conclusion that can be drawn from the data in **Figure 1** about the effectiveness of the two drugs. **1**

(e) Suggest a reason for the apparent difference in data between **Figure 1** and **Figure 2**. **1**

(f) Other than independent replication, suggest an improvement to this trial that may increase its validity. **1**

[Turn over for next question

MARKS | DO NOT WRITE IN THIS MARGIN

12. Attempt **either A or B**. Write your answer in the space below and on *page 31*.

A Describe the roles of cells of the immune system in defence against parasitic attack under the following headings.

(i) Non-specific cellular responses **3**

(ii) Specific cellular responses **5**

OR

B Discuss the role of sex chromosomes in the development of male and female mammals under the following headings.

(i) Sex determination and sex-linked patterns of inheritance **4**

(ii) X-inactivation **4**

You may use labelled diagrams where appropriate.

MARKS | DO NOT WRITE IN THIS MARGIN

ADDITIONAL SPACE FOR ANSWER to question 12

[END OF QUESTION PAPER]

X807770131

MARKS | DO NOT WRITE IN THIS MARGIN

ADDITIONAL SPACE FOR ANSWERS AND ROUGH WORK

X807770132

MARKS | DO NOT WRITE IN THIS MARGIN

ADDITIONAL SPACE FOR ANSWERS AND ROUGH WORK

X807770133

[BLANK PAGE]

DO NOT WRITE ON THIS PAGE

X807770134

[BLANK PAGE]

DO NOT WRITE ON THIS PAGE

X807770135

[BLANK PAGE]

DO NOT WRITE ON THIS PAGE

Acknowledgement of copyright
Question 2 Dr Ajay Kumar Singh/shutterstock.com

X807770136