National
Qualifications
2019

X733/77/11 Geography

TUESDAY, 28 MAY
9:00 AM – 11:30 AM

Total marks — 50

Attempt ALL questions.

You will receive credit for appropriately labelled sketch maps and diagrams.

You must use the supplementary items and tracing overlays provided for annotation or as a base for diagrams. These resources should be placed inside the front cover of your answer booklet.

You should use the atlas provided.

Write your answers clearly in the answer booklet provided. In the answer booklet you must clearly identify the question number you are attempting.

Use **blue** or **black** ink. You may use pencil for the completion of Supplementary item B — tracing overlay.

Before leaving the examination room you must give your answer booklet to the Invigilator; if you do not, you may lose all the marks for this paper.

SQA ©

X733771

MARKS

Total marks — 50

Attempt ALL questions

Question 1 — Map interpretation

To answer this question you will need to use

- Supplementary item A — Ordnance Survey (OS) Map Extract Liverpool
- Supplementary item B — tracing overlay
- the atlas provided.

You should make detailed use of the whole map extract as well as using your atlas appropriately. You should also carefully read the information in the text box.

> A new indoor concert venue is to be built in the Liverpool area to accommodate major concert tours. The existing venue, Echo Arena (343894), was built in 2008 with a seating capacity of 10,000. The new venue would have the potential to seat 20,000 which would equal the capacity of the O2 Arena in London. This venue will form a significant part of the ongoing redevelopment and regeneration of Liverpool. Planning permission would be available for both brownfield and greenfield sites.

(a) (i) On the tracing overlay (Supplementary item B) draw accurately to scale a suitable site for the venue. The size of the site, including car parking, is to be 250m by 200m. **3**

(ii) Discuss the advantages and disadvantages of your chosen site. **8**

(iii) Explain the impacts the development may have on the surrounding area. **3**

(b) Choose **two** land uses from the list below.

Allerton Golf Course (GR 4186)
Wavertree Technology Park (GR 3890)
National Trail (along the coast from GR 338904 south east to GR 360868)

For each of the chosen land uses, discuss the factors that may have influenced their location. You should use map evidence to support your answer. **6**

MARKS

Question 2 — Gathering and processing techniques

To answer this question you will need to use

- Supplementary item A — Ordnance Survey (OS) Map Extract Liverpool
- Supplementary item C.

'Making travel work for everyone'

As part of Liverpool's Regeneration Programme the city council are preparing to spend £500million on Liverpool's roads to promote the city as a healthy and safe place in which to live, work, invest and study. At the heart of this programme is a bold and ambitious target that by 2025, 10% of all journeys will be made by bicycle. To achieve this target, the council recognises that a high quality environment will need to be created and that this will involve making improvements to the infrastructure and the introduction of new initiatives.

Study the table and map on Supplementary item C.

(a) A flow-line diagram is being considered for presenting the data shown in the table. Explain how this technique could be used to process the data. You may wish to refer to Diagram 2 in your answer. **4**

Merseyside Active Travel Strategy – 'to improve the environment with infrastructure and facilities to create safe route networks for pedestrians and cyclists'.

(b) In addition to the data shown in Diagram 1, discuss **three** other ways that appropriate data could be gathered in order to plan and prioritise the next stage of Liverpool's transport regeneration programme. **6**

[Turn over for next question

MARKS

Question 3 — Geographical data handling

To answer this question you will need to use

- Supplementary item A — Ordnance Survey (OS) Map Extract Liverpool
- Supplementary item D
- the atlas provided.

In 2015, renewable energy generation was at a record-breaking level and led to a fall of 4% in the UK's annual carbon dioxide emissions. Diagram 1 shows the changes in renewable electricity generation in the UK from 2007 to 2015.

The Burbo Bank Offshore Wind Farm is located on the Burbo Flats in Liverpool Bay, at the entrance to the River Mersey (see Diagrams 2 and 3). Initially 25 wind turbines were built in 2007. Planning permission was granted in 2014 to extend the wind farm and a further 32 wind turbines were added. Each turbine is 195m tall making them amongst the tallest in the world. The wind farm became fully operational in 2017.

(a) Study Diagram 4.

A polar graph has been used to show the wind speed and direction in Liverpool Bay in number of hours per year.

Describe the patterns shown in the polar graph. **4**

(b) Study Diagrams 4 and 5.

A table has been used to show the expected monthly wind speeds in Liverpool Bay.

Evaluate the effectiveness of the polar graph **in comparison with** the table in showing wind data. **5**

(c) Study Diagrams 2 and 3.

Discuss the suitability of Burbo Bank for the location of an offshore wind farm. **6**

The town of Crosby is located on the coast to the north west of Liverpool (see Diagram 2). Crosby is an affluent area with some expensive housing, where residents have clear views of the Snowdonia Mountains in Wales.

The coastal area around Crosby has natural sand dunes, with nature reserves, which are habitats for red squirrels and bird sanctuaries.

(d) Suggest potential concerns that may arise should there be future expansion of the Burbo Banks Offshore Wind Farm. **5**

[END OF QUESTION PAPER]

[BLANK PAGE]

DO NOT WRITE ON THIS PAGE

Acknowledgement of copyright

Question 2(b) Quote is adapted from "Merseyside Active Travel Strategy."
Reproduced by kind permission of Merseytravel.

SQA has made every effort to trace the owners of copyright materials in this question paper, and seek permissions. We will be happy to incorporate any missing acknowledgements. Please contact question.papers@sqa.org.uk.

National
Qualifications
2019

X733/77/21

Geography
Supplementary items

TUESDAY, 28 MAY

9:00 AM – 11:30 AM

	Supplementary item A — OS map
X733/77/31	**Supplementary item B — tracing overlay**
X733/77/41	**Supplementary item C**
X733/77/51	**Supplementary item D**
	Spare tracing paper

SQA ©

X733772 1

A/PB

Ordnance Survey

1:25 000 Scale
Explorer Series

Four colours should appear above; if not then please return to the invigilator.
Four colours should appear above; if not then please return to the invigilator.

Extract No 2334/EXP266/275

ROADS AND PATHS — Not necessarily rights of way

- M1 or A6(M) — Motorway; Service Area; 7 Junction Number
- A 35 — Dual carriageway
- A 30 — Main road
- B 3074 — Secondary road
- Narrow road with passing places
- Road under construction
- Road generally more than 4 m wide
- Road generally less than 4 m wide
- Other road, drive or track, fenced and unfenced
- Gradient: steeper than 20% (1 in 5); 14% (1 in 7) to 20% (1 in 5)
- Ferry; Ferry Ρ – passenger only
- Path

RAILWAYS

- Multiple track; Single track — Standard gauge
- Narrow gauge or Light Rapid Transit System (LRTS) and station
- Road over; road under; level crossing
- Cutting; tunnel; embankment
- Station, open to passengers; siding

PUBLIC RIGHTS OF WAY — Not shown on maps of Scotland

- Footpath
- Bridleway
- Byway open to all traffic
- Restricted byway–not for use by mechanically propelled vehicles

The representation on this map of any other road, track or path is no evidence of the existence of a right of way

OTHER PUBLIC ACCESS

- Other routes with public access

The exact nature of the rights on these routes and the existence of any restrictions may be checked with the local highway authority. Alignments are based on the best information available

- Recreational route
- National Trail; Long Distance Route
- Permissive footpath; Permissive bridleway — See note below

Footpaths and bridleways along which landowners have permitted public use but which are not rights of way. The agreement may be withdrawn.

- Traffic-free cycle route
- 1 National cycle network route number – traffic free; on road

BOUNDARIES

- National
- County (England)
- Unitary Authority (UA), Metropolitan District (Met Dist), London Borough (LB) or District (Scotland & Wales are solely Unitary Authorities)
- Civil Parish (CP) (England) or Community (C) (Wales)
- National Park

HISTORICAL FEATURES

- Site of antiquity
- 1066 Site of battle (with date)
- VILLA Roman
- Castle Non-Roman
- Visible earthwork

Information provided by English Heritage for England and the Royal Commissions on the Ancient and Historical Monuments for Scotland and Wales

GENERAL FEATURES

- Gravel pit; Sand pit
- Other pit or quarry; Landfill site or slag/spoil heap
- Slopes
- Place of worship
- Current or former place of worship – with tower; – with spire, minaret or dome
- Building; important building
- Glasshouse
- Youth hostel
- Bunkhouse / camping barn / other hostel
- Bus or coach station
- Lighthouse; disused lighthouse;
- Beacon
- Triangulation pillar
- Mast
- Windmill; with or without sails
- Wind pump; wind turbine
- pylon / pole — Electricity transmission line
- BP Boundary post
- BS Boundary stone
- CG Cattle grid
- CH Clubhouse
- FB Footbridge
- MP; MS Milepost; milestone
- Mon Monument
- PO Post office
- Pol Sta Police station
- Sch School
- TH Town hall
- NTL Normal tidal limit
- W; Spr Well; spring

HEIGHTS AND NATURAL FEATURES

- 52 Ground survey height
- 284 Air survey height

Surface heights are to the nearest metre above mean sea level. Where two heights are shown, the first height is to the base of the triangulation pillar and the second (in brackets) to the highest natural point of the hill

Vertical face/cliff; Boulders; Loose rock; Outcrop; Scree

- Water; mud
- Sand; sand and shingle

VEGETATION

Vegetation limits are defined by positioning of symbols

- Coniferous trees
- Non-coniferous trees
- Coppice
- Orchard
- Scrub
- Bracken, heath or rough grassland
- Marsh, reeds or saltings

ACCESS LAND

- DANGER AREA — Firing and test ranges in the area. Danger! Observe warning notices
- MANAGED ACCESS — Access permitted within managed controls, for example, local byelaws.

England and Wales

- Access land boundary and tint
- Access land in wooded area
- Access information point

Portrayal of access land on this map is intended as a guide to land which is normally available for access on foot, for example access land created under the Countryside and Rights of Way Act 2000, and land managed by the National Trust, Forestry Commission and Woodland Trust.

Access for other activities may also exist. Some restrictions will apply; some land will be excluded from open access rights.

The depiction of rights of access does not imply or express any warranty as to its accuracy or completeness. Observe local signs and follow the Countryside Code.

Scotland

- National Trust for Scotland, always open
- National Trust for Scotland, limited access – observe local signs
- Forestry Commission Land
- Woodland Trust Land

In Scotland, everyone has access rights in law over most land and inland water, provided access is exercised responsibly (Land Reform [Scotland] Act 2003). **This includes walking, cycling, horse-riding and water access, for recreational and educational purposes, and for crossing land or water.** Access rights do not apply to motorised activities, hunting, shooting or fishing, nor if your dog is not under proper control.

TOURIST AND LEISURE INFORMATION

- Building of historic interest
- Boat trips
- Boat hire
- Cadw (Welsh heritage)
- Camp site/Caravan site
- Castle / fort
- Cathedral / Abbey
- Craft Centre
- Country park
- Cycle hire
- Cycle trail
- English Heritage property
- Fishing
- Forestry Commission visitor centre
- Garden / arboretum
- Golf course or links
- Historic Scotland
- Information centre, seasonal
- Horse riding
- Museum
- Mountain bike trail
- Nature reserve
- National Trust property
- Other tourist feature
- P&R Parking / Park and ride, all year / seasonal
- Picnic site
- Preserved railway
- PC Public Convenience
- Public house/s
- Recreation / leisure / sports centre
- Slipway
- Telephone (public / roadside assistance/ emergency)
- Theme / pleasure park
- Viewpoint
- Visitor centre
- Walks / trails
- Water activites
- World Heritage site or area

Diagrammatic only

Scale 1: 25 000

1 — 0 Kilometres — 1

1 — ¾ — ½ — ¼ — 0 Miles — 1

1 kilometre = 0·6214 mile; 4 centimetres to 1 kilometre (one grid square); 1 Mile = 1·6093 kilometres

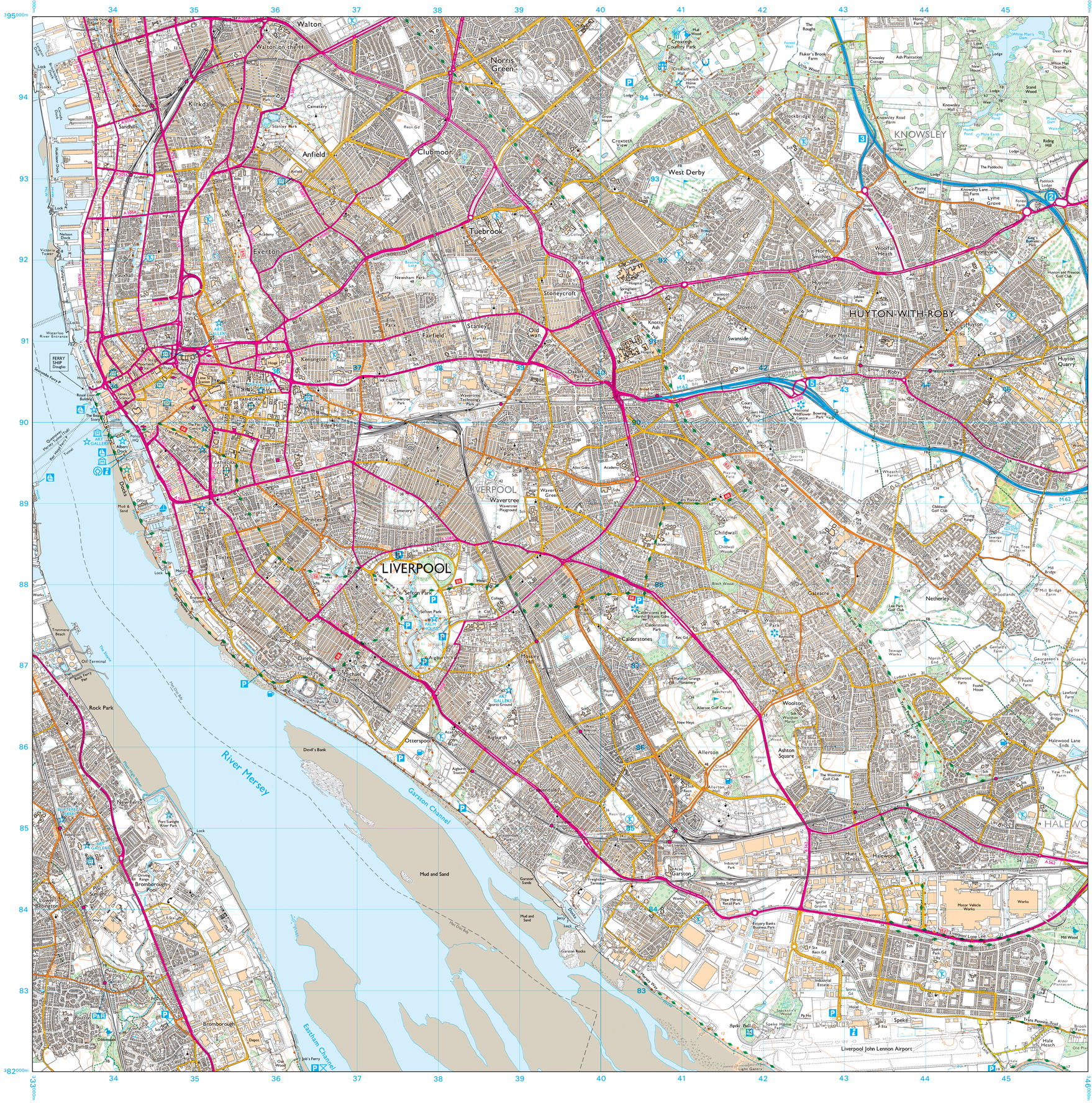
Walton
Walton on the Hill
Norris Green
Kirkdale
Sandhills
Anfield
Clubmoor
West Derby
KNOWSLEY
Tuebrook
Everton
Vauxhall
Stoneycroft
Stanley
Fairfield
Kensington
HUYTON-WITH-ROBY
Huyton
Roby
LIVERPOOL
Wavertree
Childwall
Netherley
Speke
Garston
Allerton
Woolton
Halewood
Otterspool
Aigburth
Grassendale
Mossley Hill
Calderstones
Gateacre
Rock Park
New Brighton
Bromborough
Bromborough Pool
Port Sunlight
Eastham
Ince
Hale
Hale Head
Liverpool John Lennon Airport
River Mersey
Garston Channel
Eastham Channel
Mud and Sand
Devil's Bank
Speke Hall
Mersey Wy
Mersey Link
Speke Boulevard
Speke Hall Avenue
Knowsley Lane
Lyme Grove
Woolton Rd
Hale Rd
Speke Rd
Garston Rd
Aigburth Vale
Dock Rd
Bridge Rd
Ferry Rd
Tranmere Beach
Oil Terminal
Bootle Ferry Pier
Seacombe Ferry P
Royal Liver Building
The Beatles Story
Albert Dock
Docks
Mud & Sand
Pier Head
Liverpool Ferry Terminal
Birkenhead Ferry Terminal
Woodside Ferry Terminal
Mersey Ferries
Mersey Link
Mersey Way
Light Gantry
Job's Ferry
Chq Wood
Depot
Sewage Works
Factory
Works
Motor Vehicle Works
Industrial Park
Freightliner Terminal
Garston Docks
Garston Sands
Mud and Sand
Jetty
Lock
Port Sunlight River Park
Golf Driving Range
Bromborough Rd
Bebington Rd
Tranmere Rd
Birkenhead Rd
Prenton Rd
Upton Rd
Woodchurch Rd
Pensby Rd
Thingwall Rd
Knowsley Rd
Prescot Rd
Eccleston Rd
Rainhill Rd
Tarbock Rd
Huyton Lodge Rd
Huyton Quarry
Hale Bank
Hale Village
Speke Park
Speke Hall Golf Course
Speke Hall Farm
Speke Hall Estate
Speke Hall Avenue
Speke Boulevard
Speke Rd
Garston Rd
Aigburth Vale
Dock Rd
Bridge Rd
Ferry Rd
Tranmere Rd
Birkenhead Rd
Prenton Rd
Upton Rd
Woodchurch Rd
Pensby Rd
Thingwall Rd
Knowsley Rd
Prescot Rd
Eccleston Rd
Rainhill Rd
Tarbock Rd
Huyton Lodge Rd

Full name of centre

Name of candidate

Date of birth

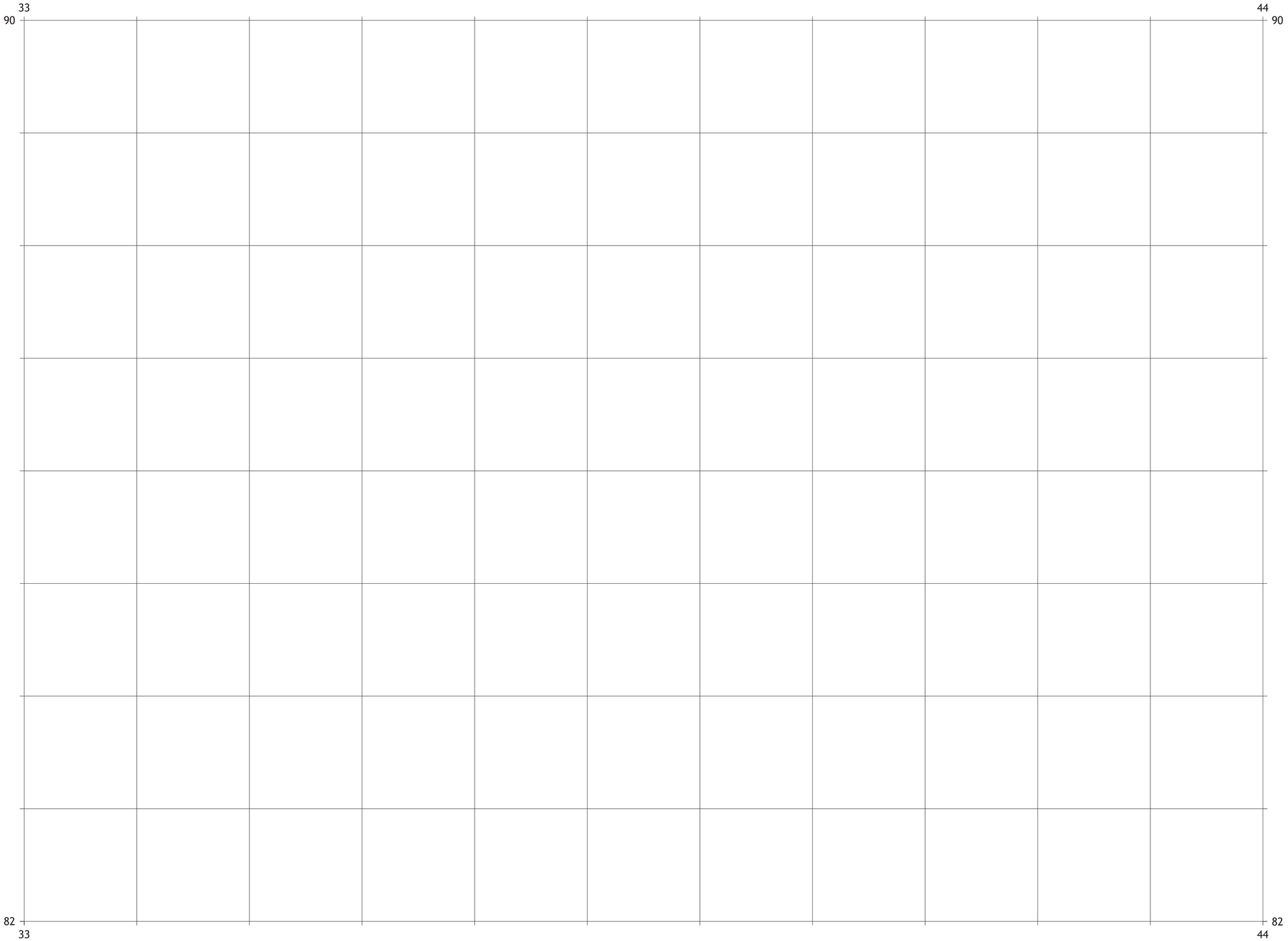

National
Qualifications
2019

X733/77/41

Geography
Supplementary item C
for Q2

TUESDAY, 28 MAY
9:00 AM – 11:30 AM

©

X7337741

A/PB

SUPPLEMENTARY ITEM C

Diagram 1 Cyclists on selected urban routes in Liverpool (average daily number, 2016)

Traffic counting station number	Road number	Average daily number of cyclists travelling to CBD
1	A5036	38
2	A5038	165
3	A580	145
4	A580	48
5	A5058	57
6	A5049	80
7	A57	200
8	A5047 (A5080)	121
9	A562	128
10	A5037	58

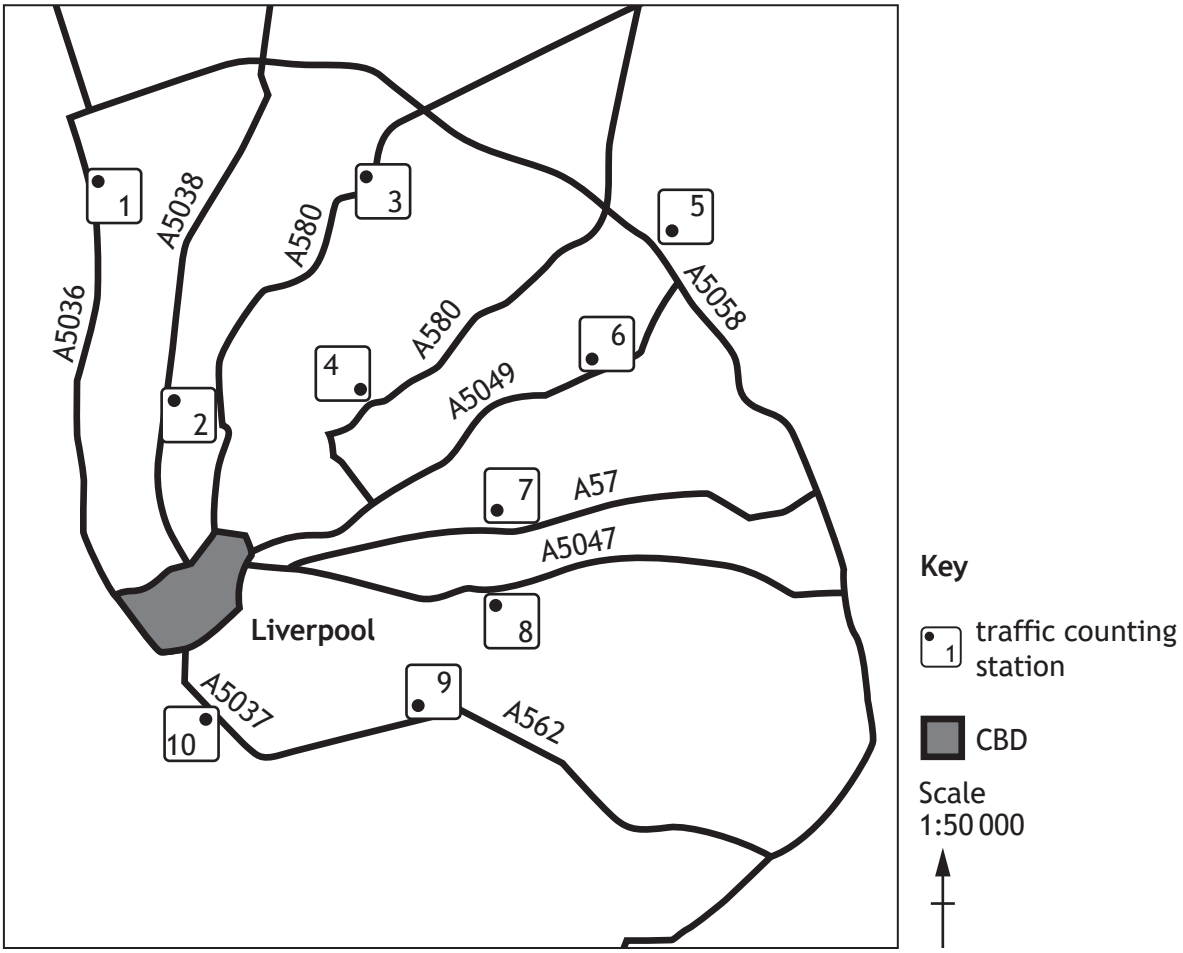

Diagram 2 Selected urban roads and traffic counting stations

[END OF SUPPLEMENTARY ITEM C]

National
Qualifications
2019

X733/77/51

Geography
Supplementary item D
for Q3

TUESDAY, 28 MAY

9:00 AM – 11:30 AM

©

X733775 1

A/PB

SUPPLEMENTARY ITEM D

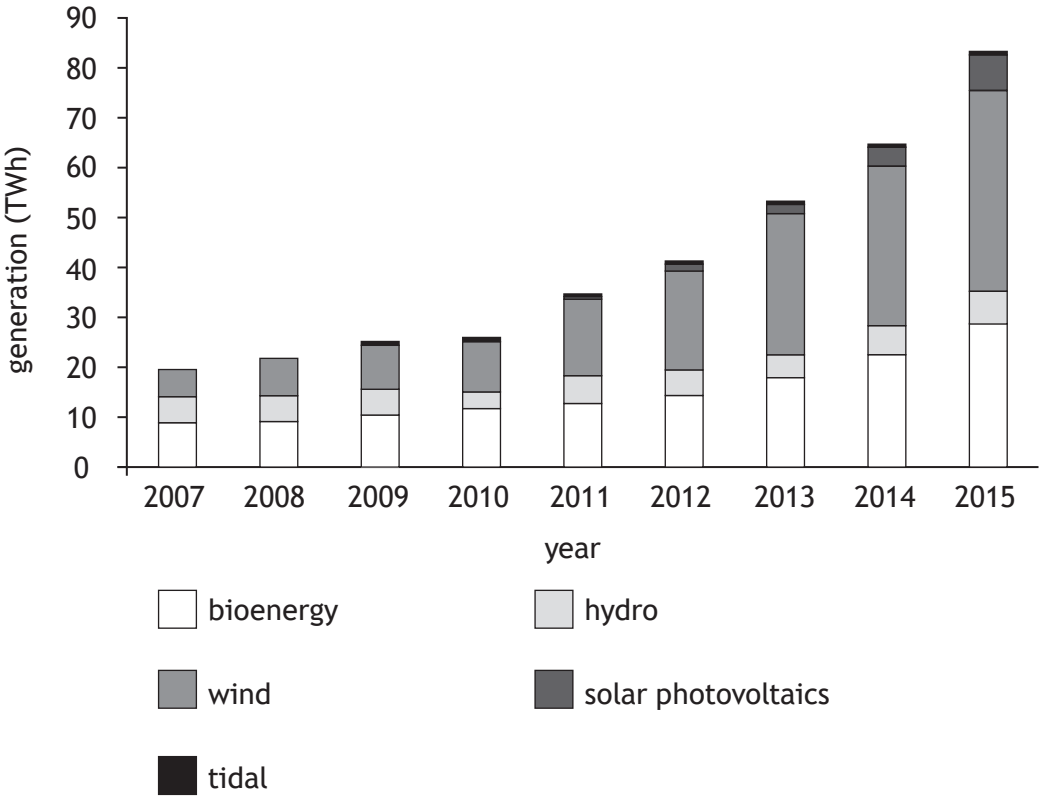

Diagram 1 Changes in renewable electricity generation in the UK from 2007 to 2015

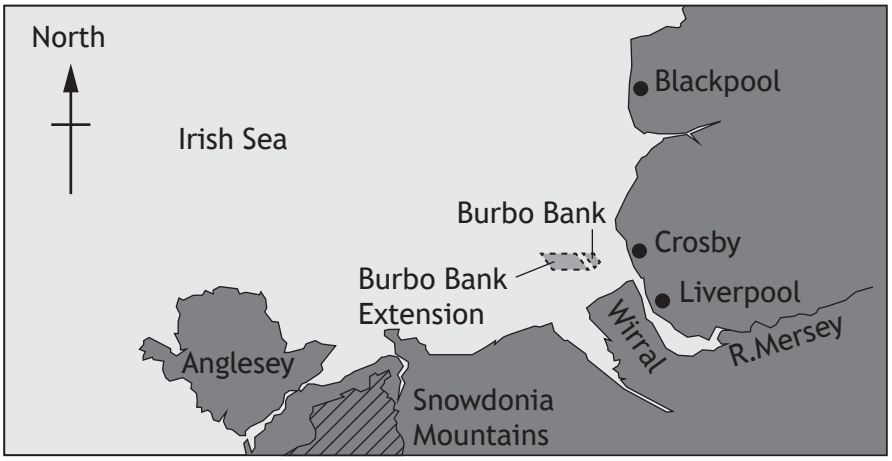

Diagram 2 Location of Burbo Bank Offshore Wind Farm

SUPPLEMENTARY ITEM D (continued)

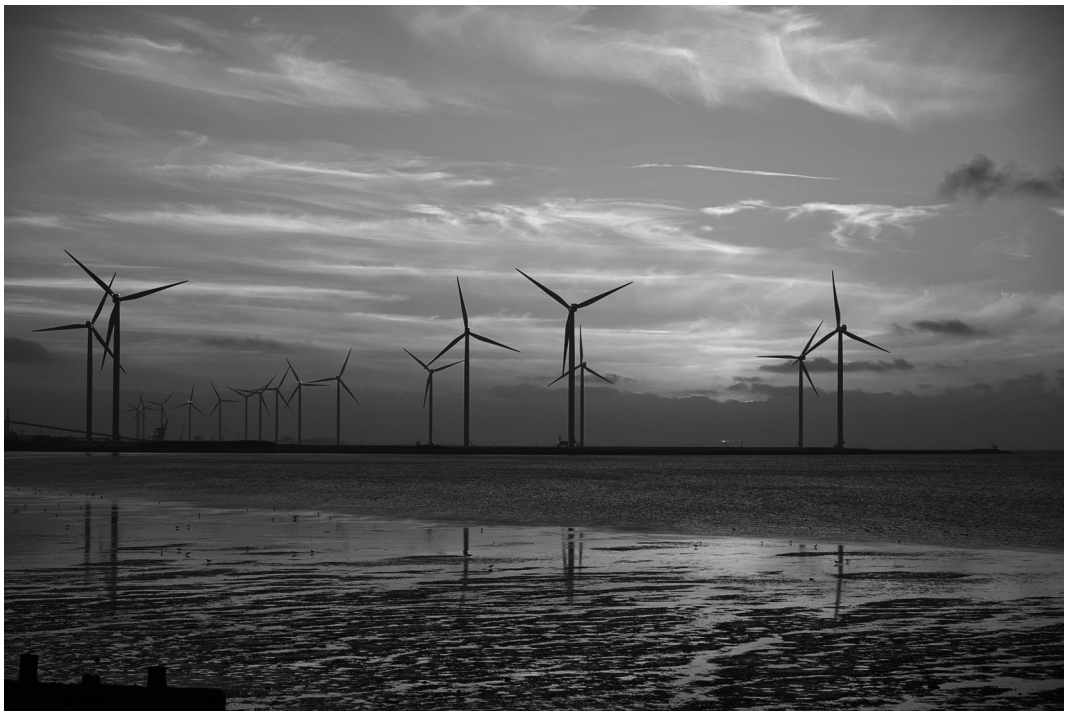

Diagram 3 A view towards the Burbo Bank Offshore Wind Farm (taken from the Wirral coast)

[Turn over for Diagram 4

SUPPLEMENTARY ITEM D (continued)

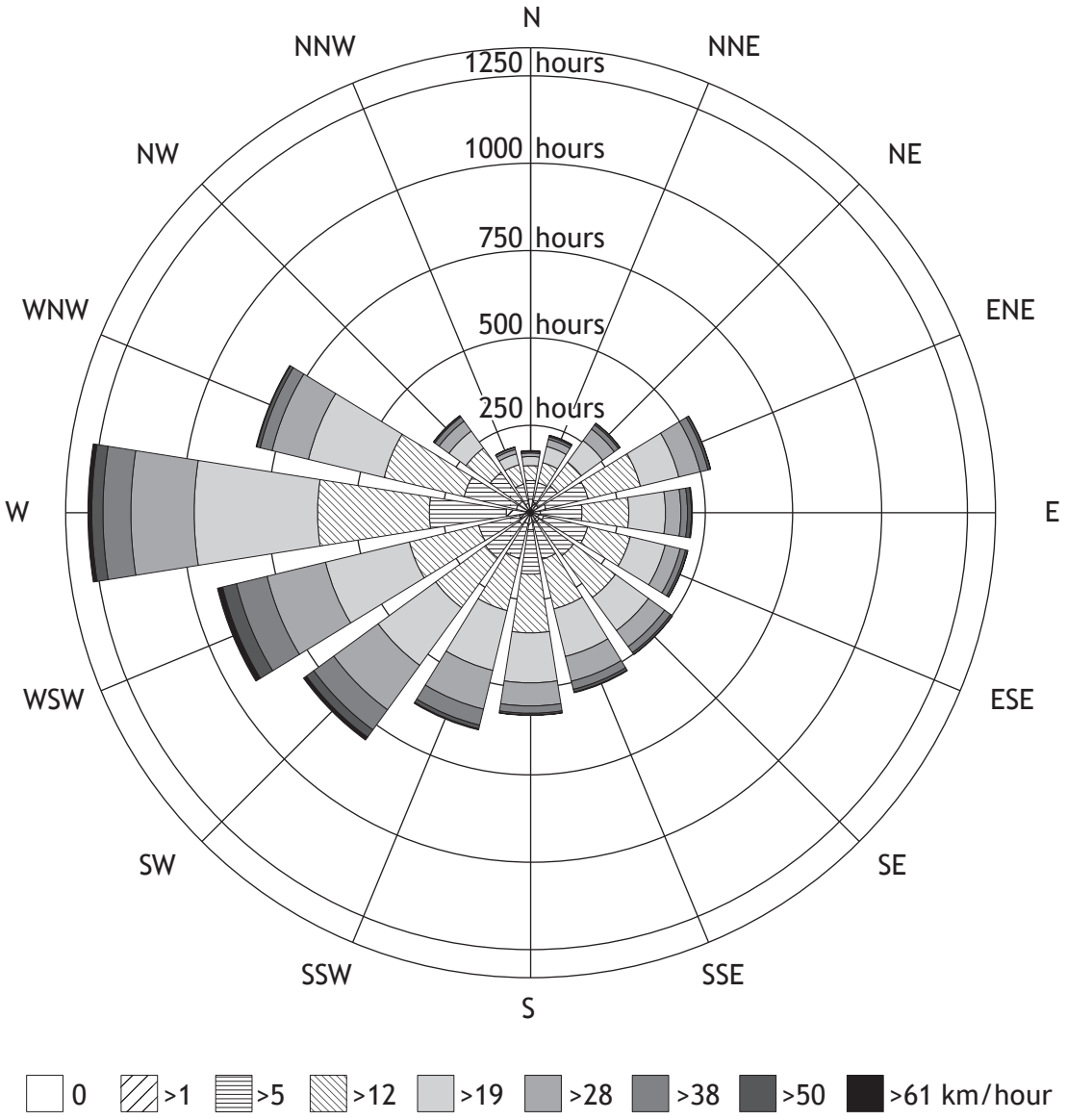

Diagram 4 Polar graph to show annual wind speed and direction in Liverpool Bay (number of hours per year)

SUPPLEMENTARY ITEM D (continued)

Diagram 5 A table to show expected monthly wind speeds in Liverpool Bay (km/hour)

Wind speed km/hour	J	F	M	A	M	J	J	A	S	O	N	D
0–1	0	0	0	0	0	0	0	0	0	0	0	0
2–5	0	0	0	0	0	0	0	0	0	0	0	0
6–12	0	1	0	1	1	2	1	1	2	1	1	1
13–19	4	3	4	6	7	8	9	8	8	6	4	4
20–28	6	6	8	10	12	13	14	14	11	9	8	6
29–38	7	6	8	8	8	6	6	7	7	9	8	7
39–50	6	6	6	4	3	1	1	1	2	4	6	7
51–60	5	4	4	1	0	0	0	0	0	2	2	4
61+	3	2	1	0	0	0	0	0	0	0	1	2

[END OF SUPPLEMENTARY ITEM D]

[BLANK PAGE]

DO NOT WRITE ON THIS PAGE

[BLANK PAGE]

DO NOT WRITE ON THIS PAGE

[BLANK PAGE]

DO NOT WRITE ON THIS PAGE

Acknowledgement of copyright
Diagram 5 https://www.energetskiportal.rs/wp-content/uploads/2016/11/sunset-2469106_1920.jpg