FOR OFFICIAL USE

National Qualifications 2019

Mark

X835/76/01 Graphic Communication

TUESDAY, 21 MAY

1:00 PM – 3:30 PM

X835760 1

Fill in these boxes and read what is printed below.

Full name of centre

Town

Forename(s)

Surname

Number of seat

Date of birth

Day

Month

Year

Scottish candidate number

Total marks — 90

Attempt ALL questions.

All dimensions are in mm.

All technical sketches and drawings use third angle projection.

You may use rulers, compasses or trammels for measuring.

In all questions you may use sketches and annotations to support your answer if you wish.

Write your answers clearly in the spaces provided in this booklet. Additional space for answers is provided at the end of this booklet. If you use this space you must clearly identify the question number you are attempting.

Use **blue** or **black** ink.

Before leaving the examination room you must give this booklet to the Invigilator; if you do not, you may lose all the marks for this paper.

SQA ©

X835760101

Total marks — 90

Attempt ALL questions

MARKS | DO NOT WRITE IN THIS MARGIN

1.

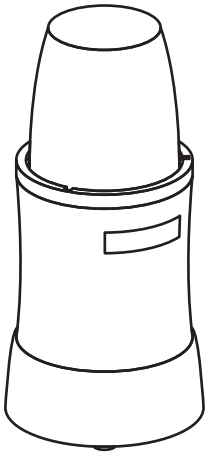

Figure 1

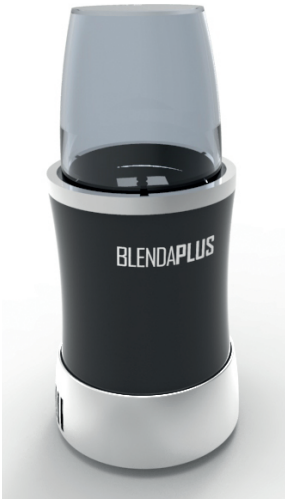

Figure 2

Graphics of a new blender are shown below in **Figures 1 and 2**.

(a) Describe two illustration/3D rendering techniques applied to produce the realistic looking graphic shown in **Figure 2**. **2**

(b)

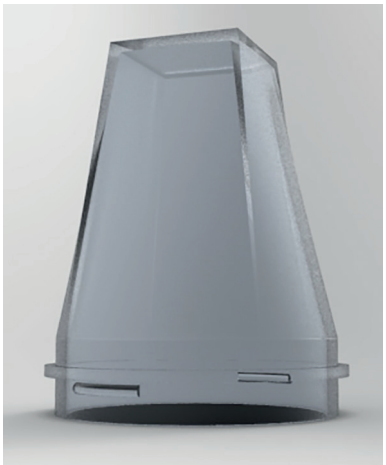

An alternative design is shown below for the plastic cup component. The CAD technician decides to produce this component in **two stages**.

Alternative cup design

MARKS | DO NOT WRITE IN THIS MARGIN

1. (b) (continued)

(i) You must use the additional information provided on the **supplementary sheet for use with question 1 (b) (i)** to answer this question.

Describe, using 3D CAD modelling techniques, how the technician would complete **Stage 1** as shown in the working drawings. **6**

You may use sketches to support your answer.

MARKS | DO NOT WRITE IN THIS MARGIN

1. (b) (continued)

(ii) You must use the additional information provided on the **supplementary sheet for use with question 1 (b) (ii)** to answer this question.

The CAD technician adds additional features to allow the lid to lock into position, shown in red in **Stage 2**.

Describe how, **using only the 'revolve' 3D modelling technique**, the CAD technician created the additional features. **5**

[Turn over for next question

DO NOT WRITE ON THIS PAGE

DO NOT WRITE IN THIS MARGIN

1. (continued)

(c)

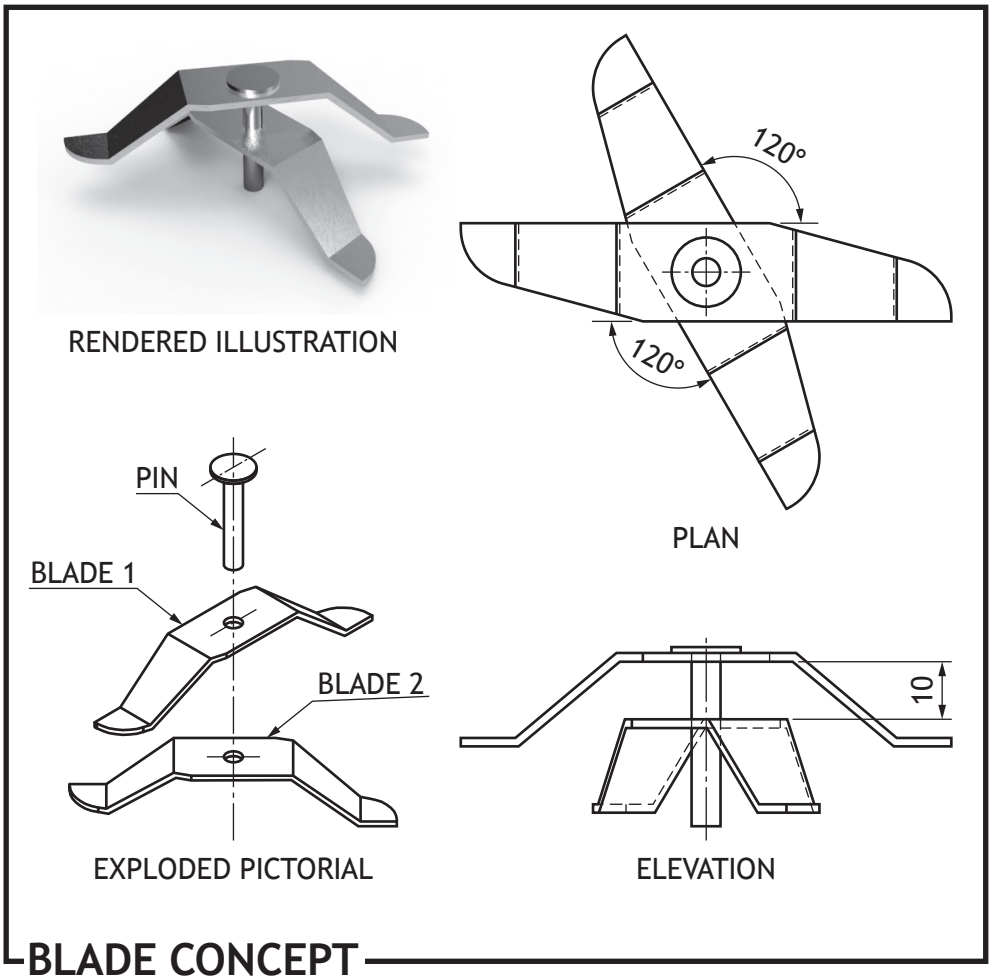

A concept design for the blade sub-assembly for the blender is produced. The two blades shown have been constrained to the pin using 3D CAD modelling software.

BLADE CONCEPT

1. (c) (continued)

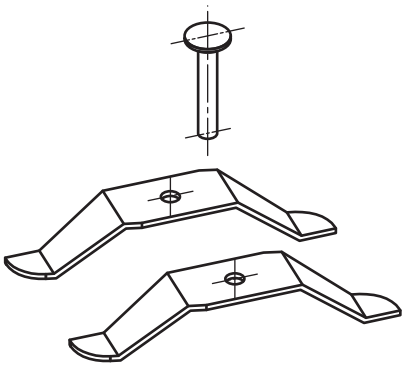

Figure 1

Describe the steps required to constrain the blades and pin to each other. You may annotate **Figure 1** to help with your answer. **4**

MARKS | DO NOT WRITE IN THIS MARGIN

2.

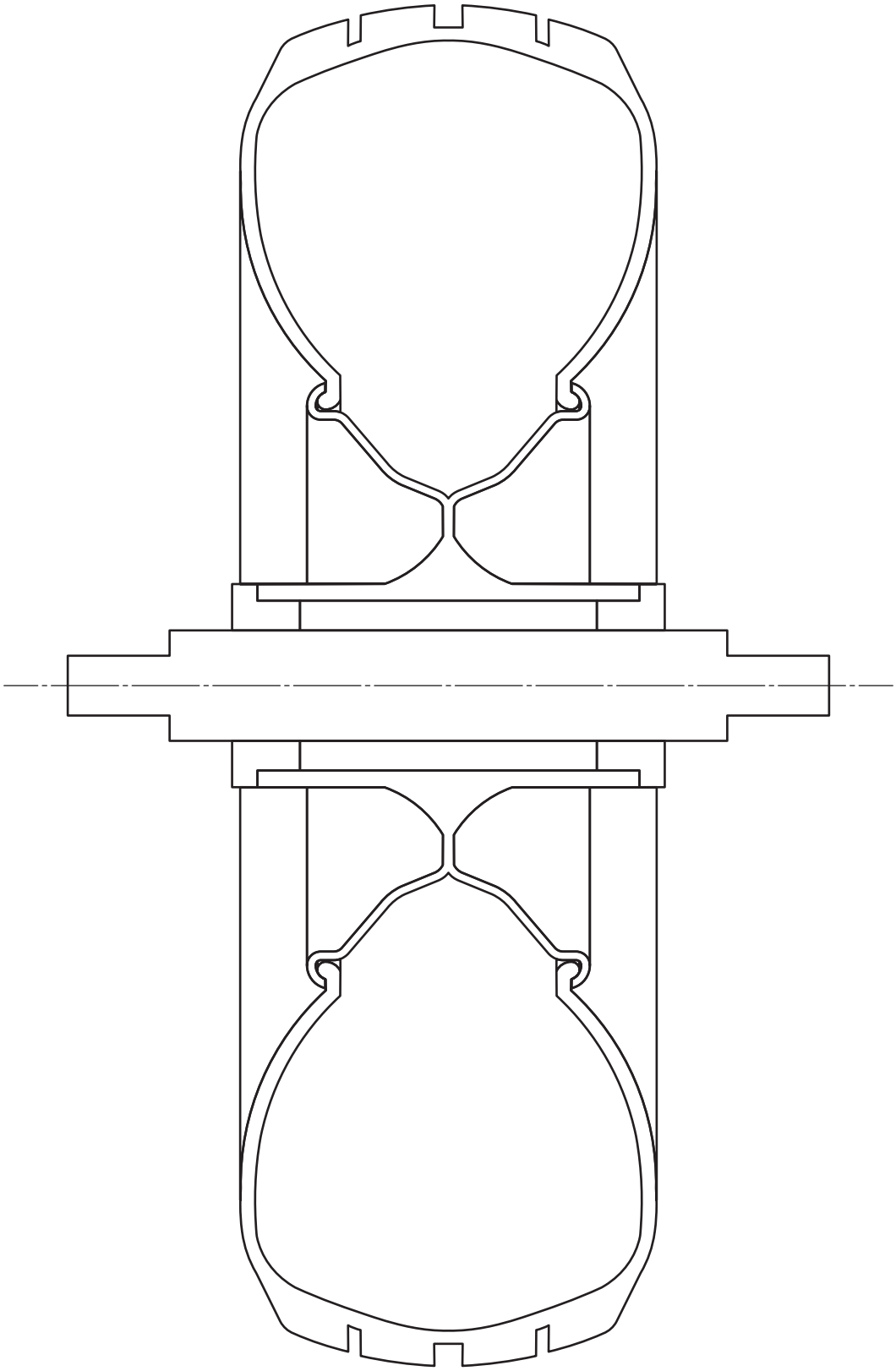

An incomplete enlarged sectional view of a wheel assembly is given below. Using the information provided on the **supplementary sheet for use with question 2**, complete the sectional view by adding appropriate hatching. **4**

SECTION A-A

MARKS | DO NOT WRITE IN THIS MARGIN

3. A graphic designer is producing content for Scotrock, a new Scottish music festival. The logo designs below are exported as **vector** files.

Version 1

SCTRCK
SCOTLAND ROCKS

Version 2

SCTRCK
SCOTLAND ROCKS

(a) (i) Describe **two** advantages of exporting the logo shown in the **vector** format, as opposed to **raster**. **2**

(ii) State the name of a **vector** file extension which the logo could be exported as. **1**

(iii) The graphic design company operate a **paperless office**. Describe **two** advantages for the company of operating a paperless office. **Do not** include environmental benefits from reduced paper. **2**

[Turn over

3. (continued)

MARKS | DO NOT WRITE IN THIS MARGIN

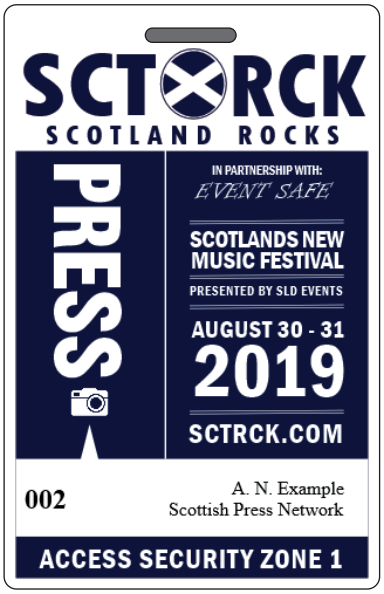

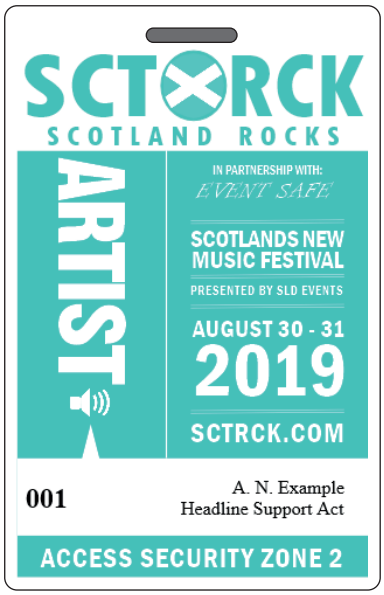

A draft graphic for the festival security passes is shown above.

(b) (i) Describe two instances where the designer has used **line** to enhance the layout of the graphic. **2**

(ii) Describe two instances where the designer has used **alignment** in the graphic. **2**

(iii) Explain how the designer has used **balance** in the graphic. **2**

X835760110

3. (b) (continued)

MARKS | DO NOT WRITE IN THIS MARGIN

(iv) Describe two instances where the designer has created **contrast** in the graphic. **2**

(c)

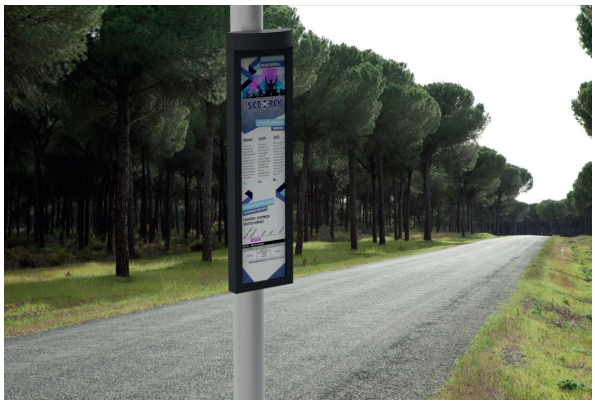

The designer presents a proposal for a bus timetable design as shown below.

(i) State **two** advantages of using a **sited environment** when presenting desktop publishing work to clients. **2**

(ii) The festival organisers decide to use digital screens to display the bus timetable instead of printing them. Describe **three** advantages to the festival organisers of using digital screens over traditional printed timetables. **3**

3. (continued)

MARKS | DO NOT WRITE IN THIS MARGIN

(d) You must use the graphic provided on the **supplementary sheet for use with question 3 (d)** to answer this question.

(i) Describe how the designer has used **texture** to enhance the impact of the graphic. **2**

(ii) Describe two ways the designer has used **depth** within the publication. **2**

(iii) Describe two ways the designer has used **emphasis** within the publication. **2**

(iv) Describe two ways the designer has used **unity** within the publication. **2**

MARKS | DO NOT WRITE IN THIS MARGIN

3. (d) (continued)

(v) Explain two ways the designer has used **grid structure** within the publication. **2**

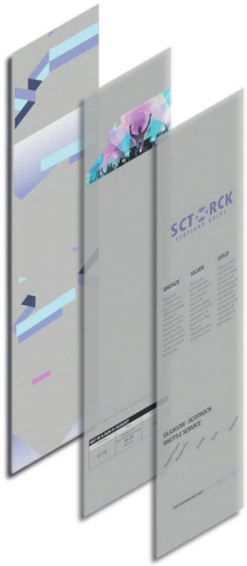

The layout was produced using layers in desktop publishing software.

(vi) Describe **two** advantages to the graphic designer of using layers to produce this layout. **2**

[Turn over

DO NOT WRITE IN THIS MARGIN

4. Parts for a retractable kickstand for a scooter are shown below.

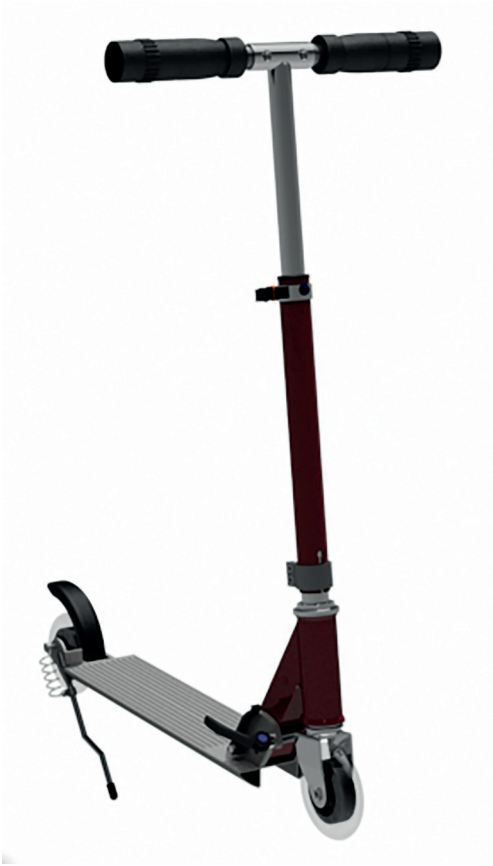

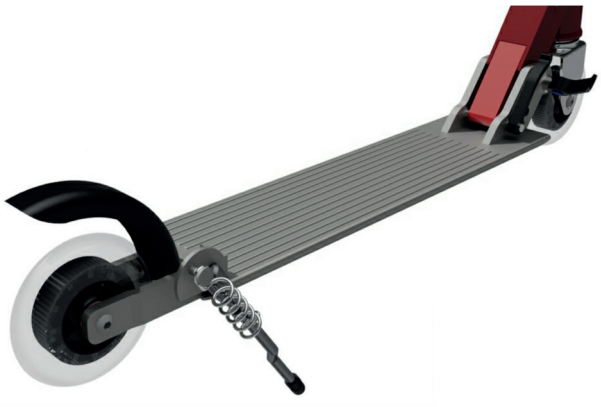

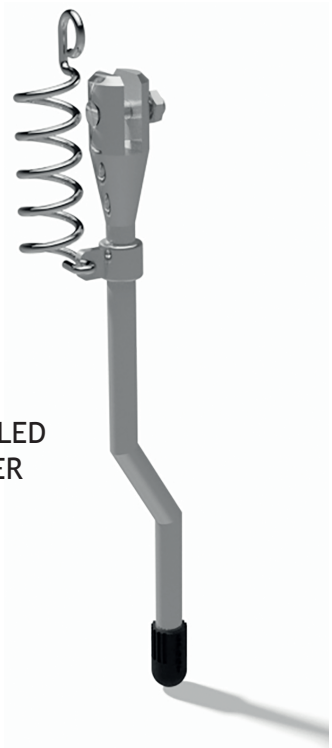

ASSEMBLED RENDER

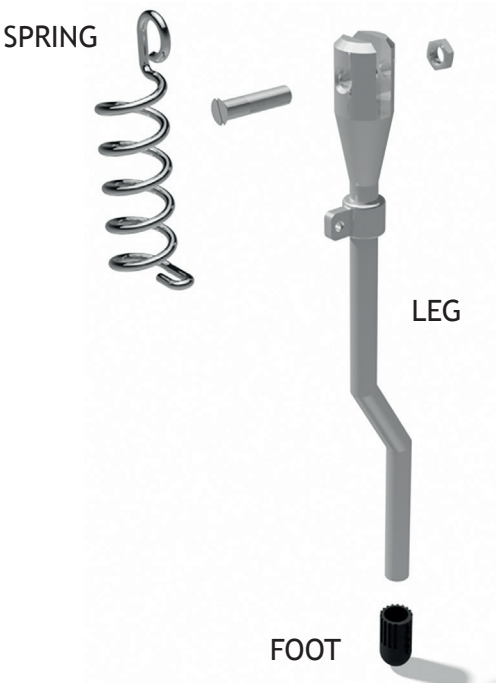

EXPLODED RENDER

4. (continued)

MARKS | DO NOT WRITE IN THIS MARGIN

(a)

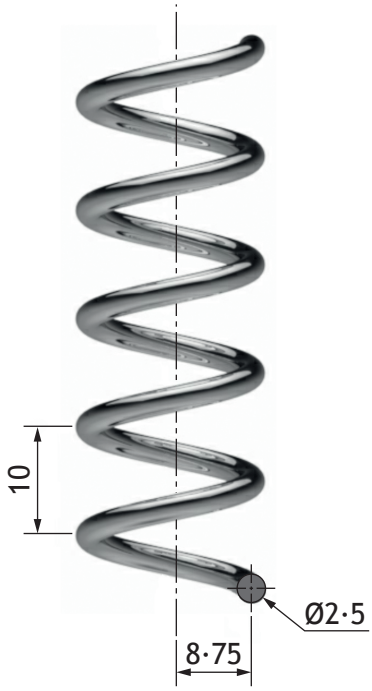

The spring was modelled as a separate component using 3D CAD.
Describe the 3D CAD modelling technique used to model the spring.
You must make reference to the dimensions given.
You may use sketches to illustrate your answer. **3**

4. (continued) MARKS DO NOT WRITE IN THIS MARGIN

(b)

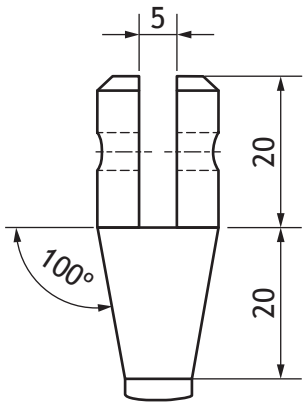

The leg was 3D CAD modelled as a single component.

Describe the modelling techniques used to generate the component.

You may use sketches to illustrate your answer. **6**

DETAIL VIEW B
(1:1)

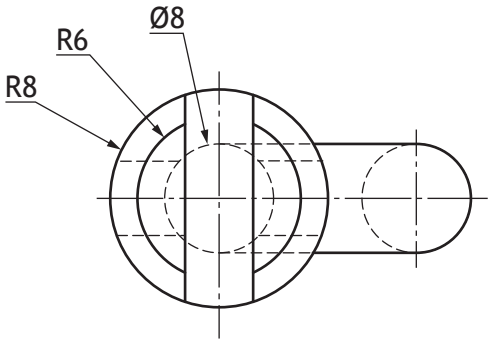

DETAIL VIEW A
(2:1)

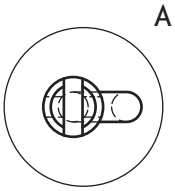

PLAN

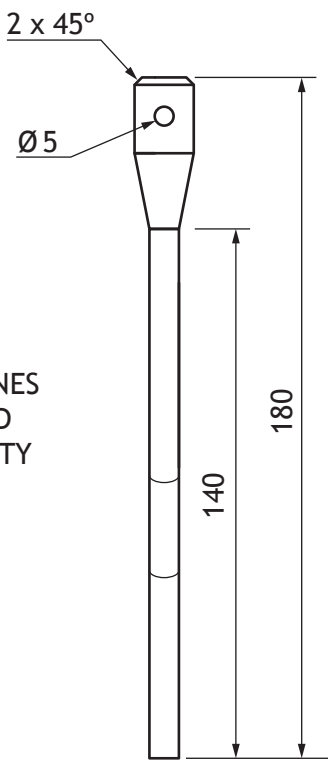

CENTRE LINES
REMOVED
FOR CLARITY

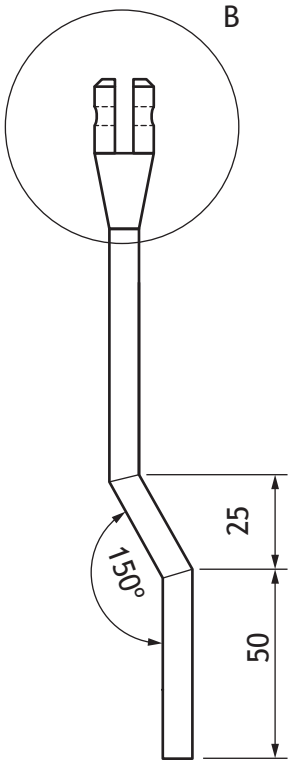

END ELEVATION ELEVATION SCALE 1:2

4. (b) (continued)

MARKS

DO NOT WRITE IN THIS MARGIN

X835760117

4. (continued)

MARKS | DO NOT WRITE IN THIS MARGIN

(c)

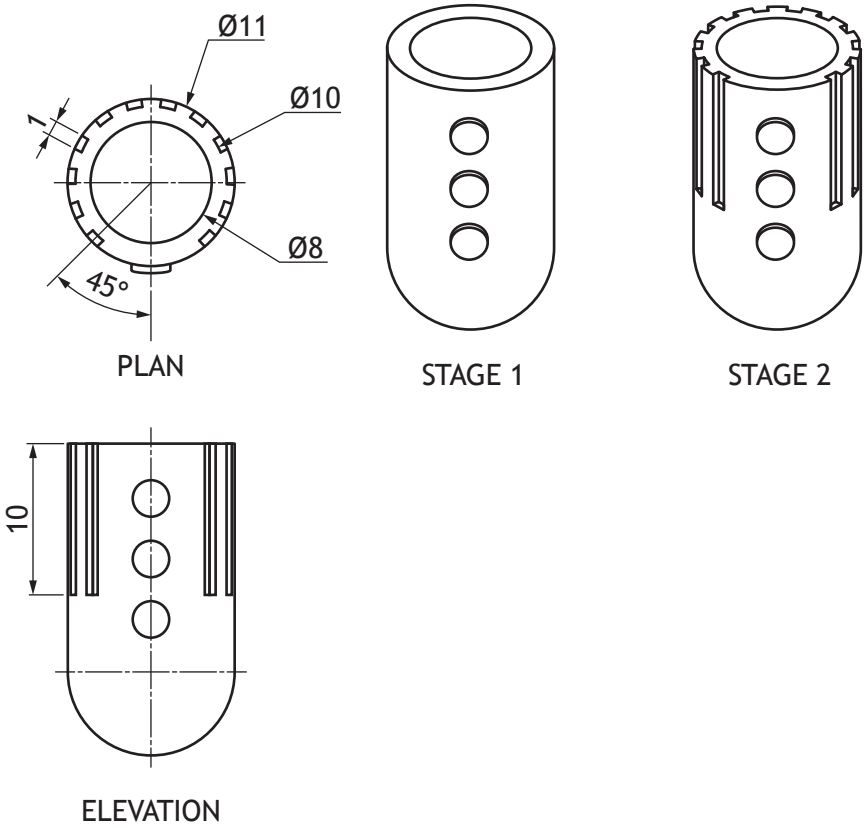

The foot was 3D CAD modelled using the revolve command.

Describe the modelling edit used to complete the component from Stage 1 to Stage 2.

You may use sketches to illustrate your answer. **3**

4. (continued)

The kickstand is connected to the scooter by an M5 countersink head screw. The length of the thread is 14mm.

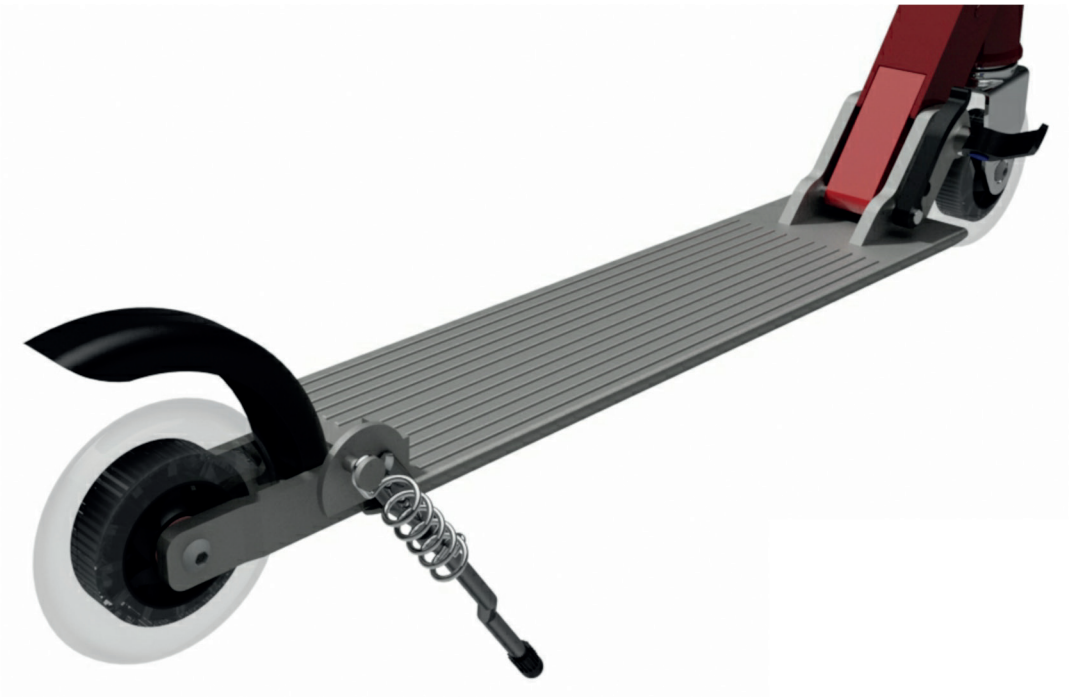

(d)

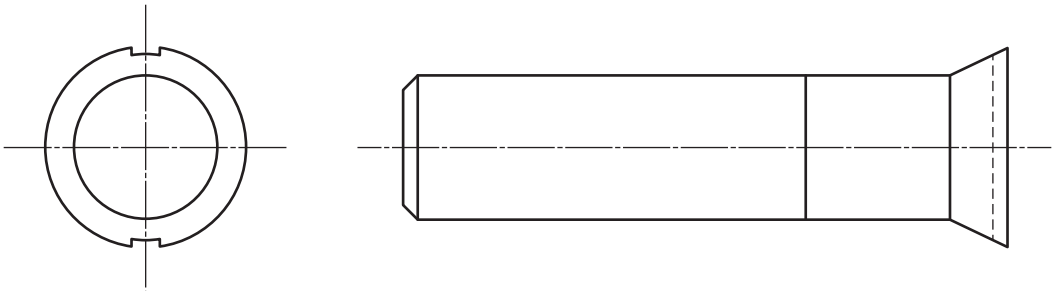

Apply to the views below the correct British Standard conventions for

(i) the diameter of the bolt **1**

(ii) the length of the thread **1**

(iii) the convention for a thread. **2**

4. (continued)

(e)

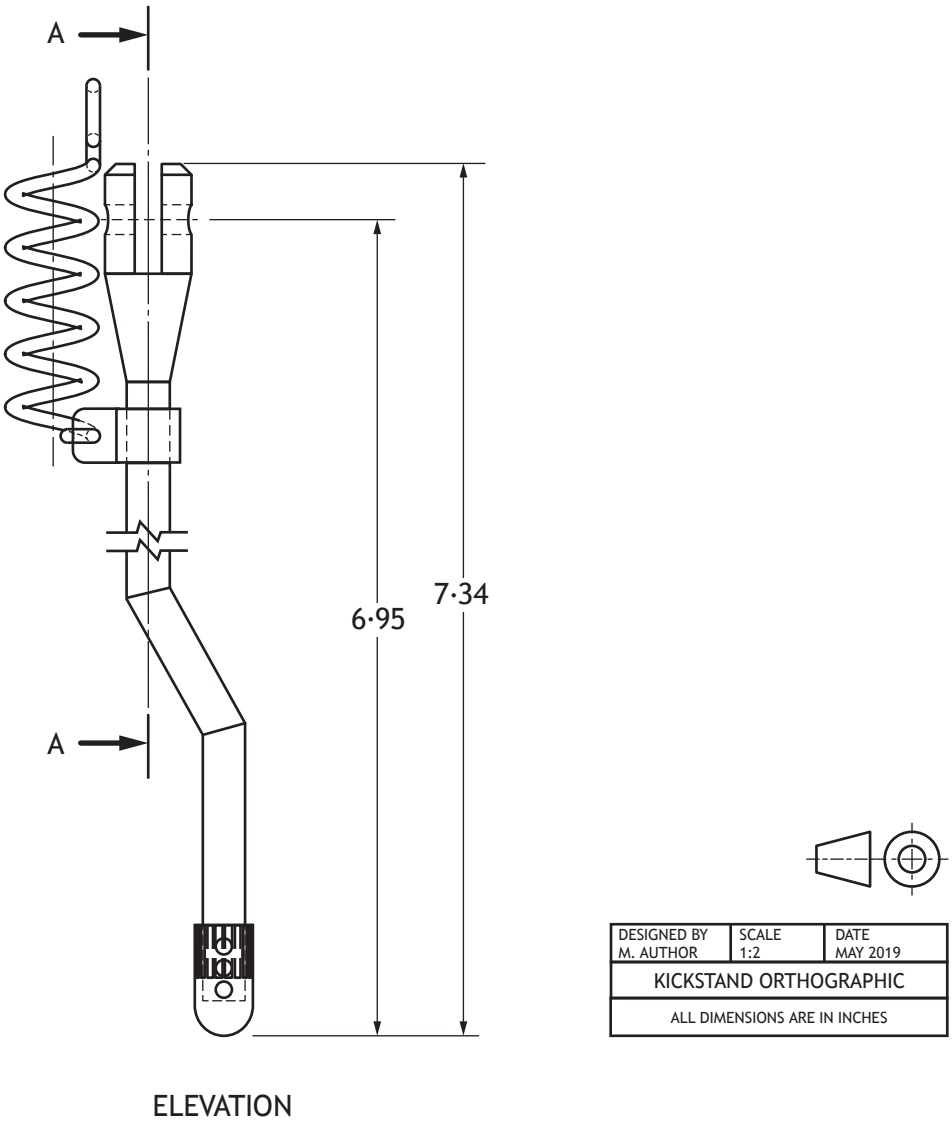

The assembly technician downloads an orthographic drawing from the company network. The technician immediately notices some issues with the drawing.

Identify from the drawing, **five** errors which are not correct to British Standard conventions. **5**

[Turn over for next question

DO NOT WRITE ON THIS PAGE

DO NOT WRITE IN THIS MARGIN

5.

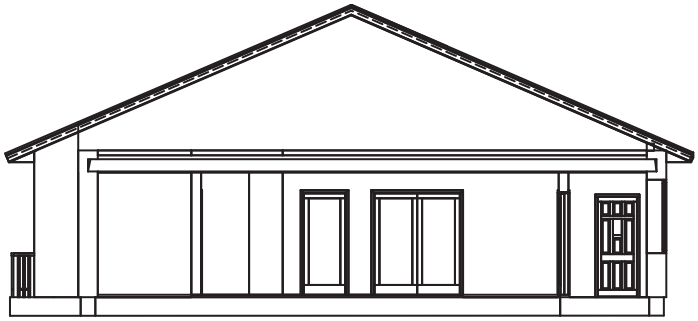

Figure 1

A design company has produced a range of graphics for a music festival.

During the planning process three of the graphics were submitted.

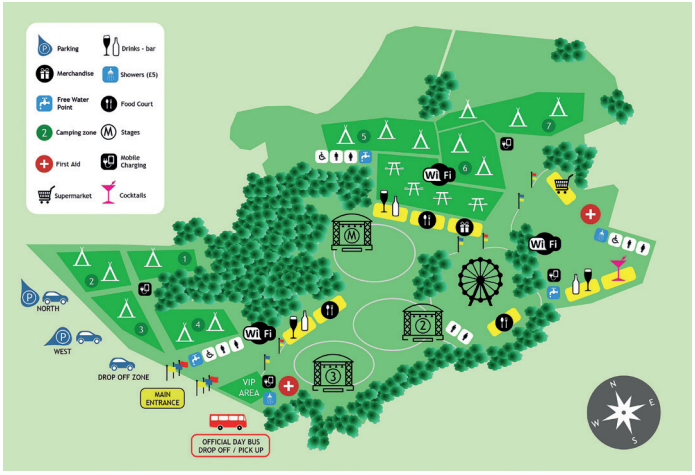

Figure 2

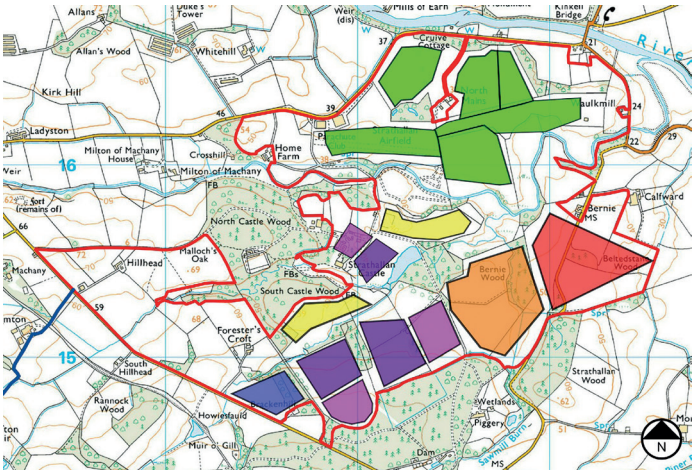

Figure 3

MARKS | DO NOT WRITE IN THIS MARGIN

5. (continued)

(a) Explain, with reference to preliminary, production and promotional graphics, the purpose of **Figures 1, 2 and 3**. **3**

Figure 1

Figure 2

Figure 3

(b) State **three** features which should be shown on a British Standards location plan. **3**

5. (continued)

MARKS | DO NOT WRITE IN THIS MARGIN

(c) Changes, shown in the Proposed Plan and Final Plan, were made during the planning stage. With reference to the graphics below, identify two reasons the camping areas marked with an X have been relocated. **2**

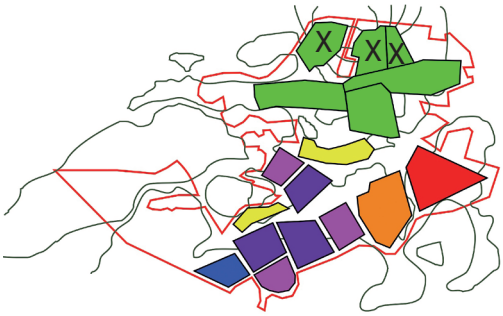

PROPOSED PLAN

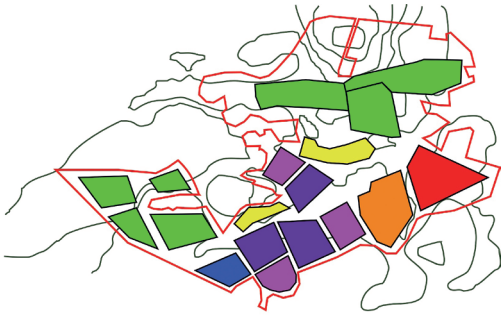

FINAL PLAN

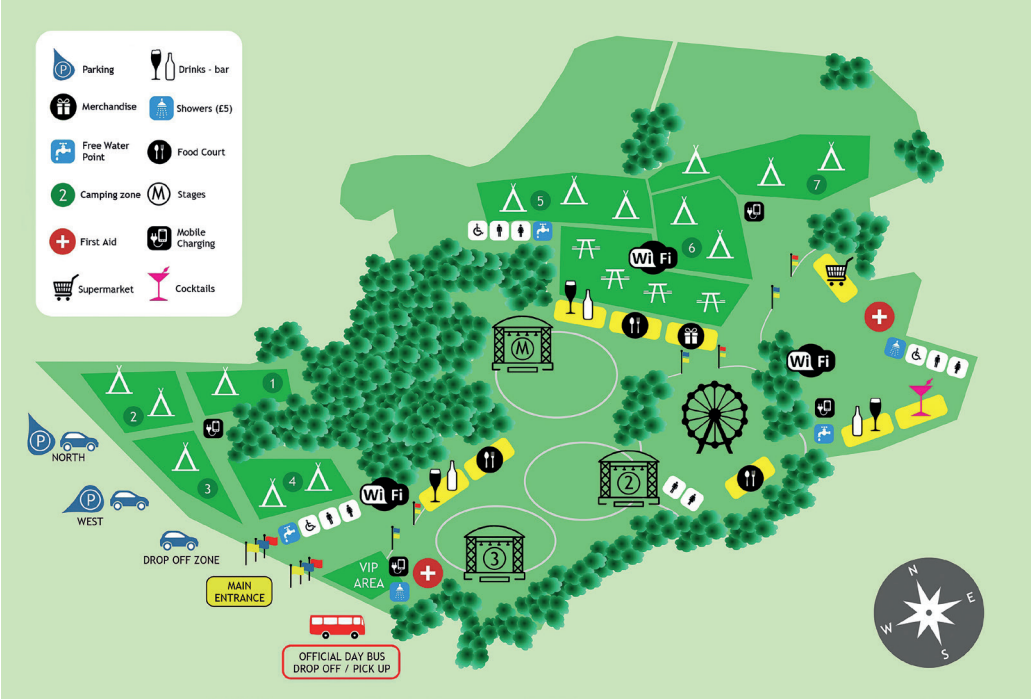

5. (continued)

MARKS | DO NOT WRITE IN THIS MARGIN

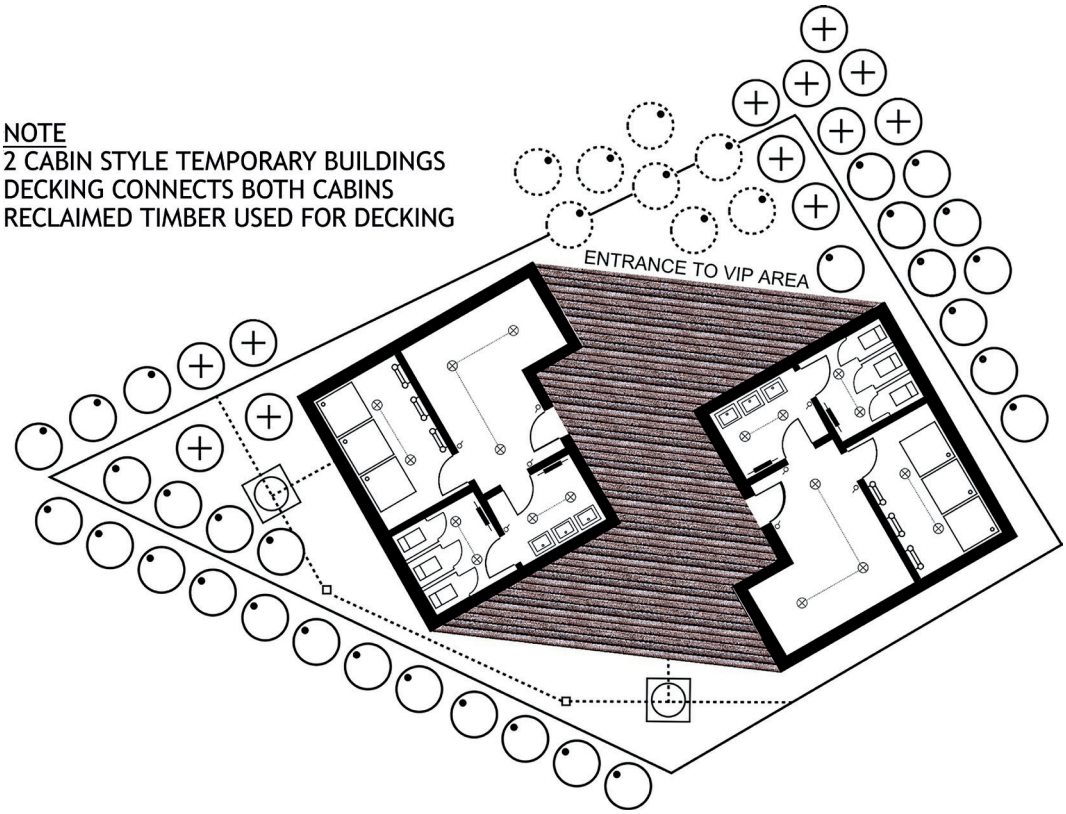

The site plan for the VIP area is shown below.

Architects had to plan around the existing environment, to create two temporary buildings and an outdoor wooden decking area.

(d) State how many existing trees are within the VIP boundary. **1**

(e) The site plan shows some existing trees had to be removed.

State a reason why this was necessary. **1**

(f) Describe how the architect has considered the environmental aspect of the site. **2**

5. (continued)

(g) State **two** factors that influence the choice of scale in a floorplan. **2**

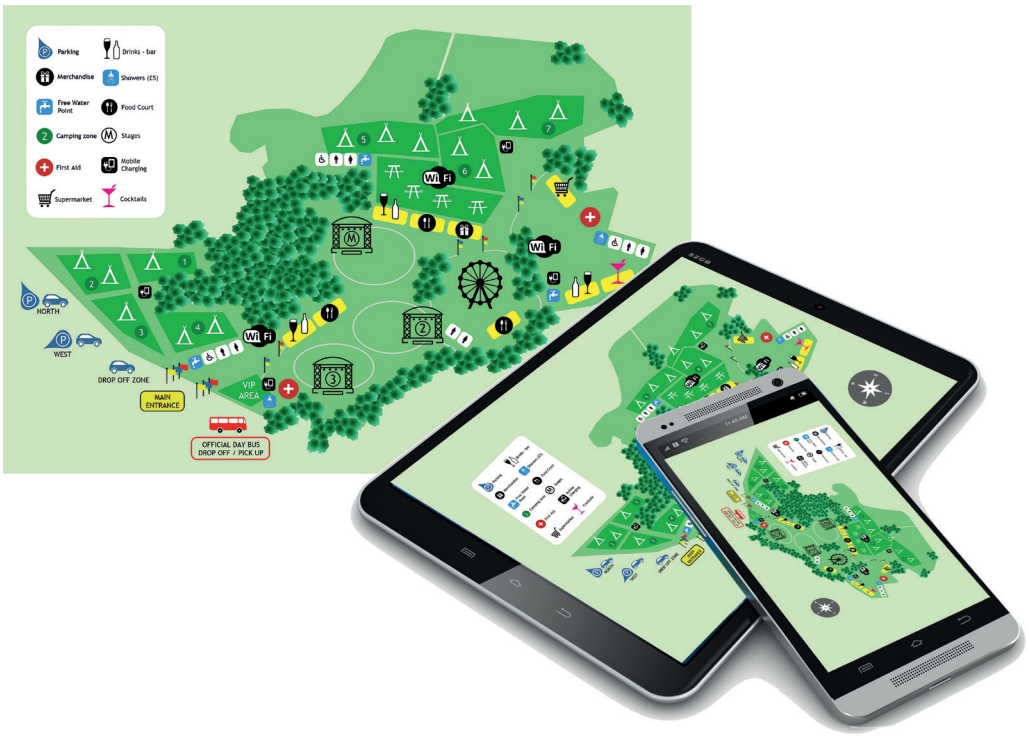

(h) The company plans to have both a hardcopy and electronic version of the festival site plan as shown above.

State **two** things that the designer would have to consider when making the site plan suitable for a range of electronic devices. **2**

MARKS | DO NOT WRITE IN THIS MARGIN

5. (continued)

(i) The company has set up a website and social media link for the event, allowing festival goers to connect with fellow attendees and those not in attendance.

Describe why the companies promoting and advertising the event may like this live link. **2**

[END OF QUESTION PAPER]

MARKS | DO NOT WRITE IN THIS MARGIN

ADDITIONAL SPACE FOR ANSWERS

X835760128

MARKS | DO NOT WRITE IN THIS MARGIN

ADDITIONAL SPACE FOR ANSWERS

X835760129

[BLANK PAGE]

DO NOT WRITE ON THIS PAGE

X835760130

[BLANK PAGE]

DO NOT WRITE ON THIS PAGE

X835760131

[BLANK PAGE]

DO NOT WRITE ON THIS PAGE

Acknowledgement of copyright

Question 3(d) ProfyArt/shutterstock.com

Question 5(h) Oleksiy Mark/shutterstock.com

X835760132

National
Qualifications
2019

X835/76/11

Graphic Communication
Supplementary sheets

TUESDAY, 21 MAY
1:00 PM – 3:30 PM

Supplementary sheets for use with questions 1 (b) (i) and (ii), 2 and 3 (d).

©

X835761 1

A/SA

STAGE 1

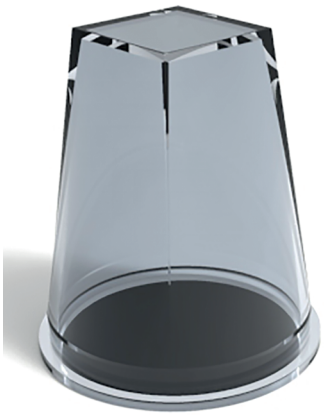

RENDERED ILLUSTRATION

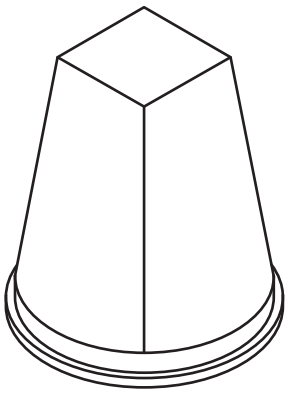

PICTORIAL VIEW

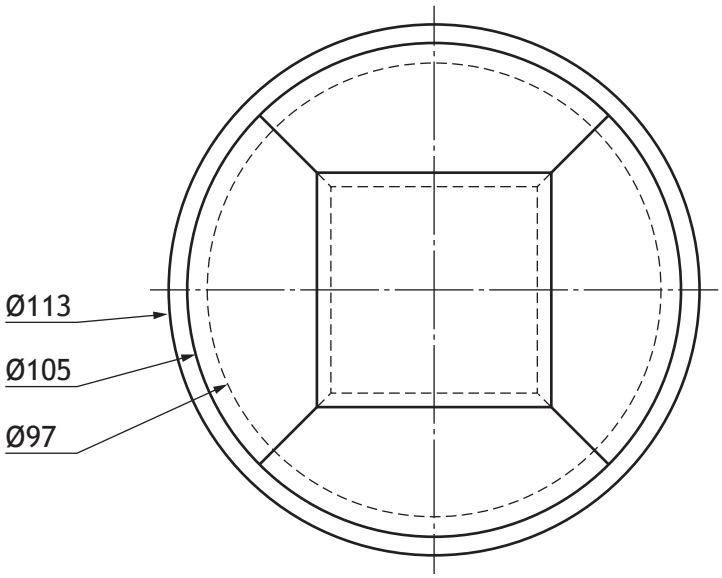

PLAN

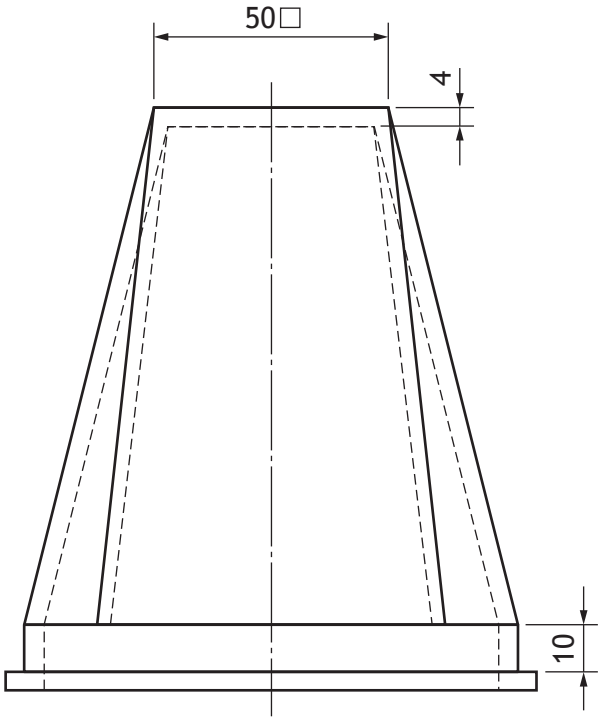

END ELEVATION

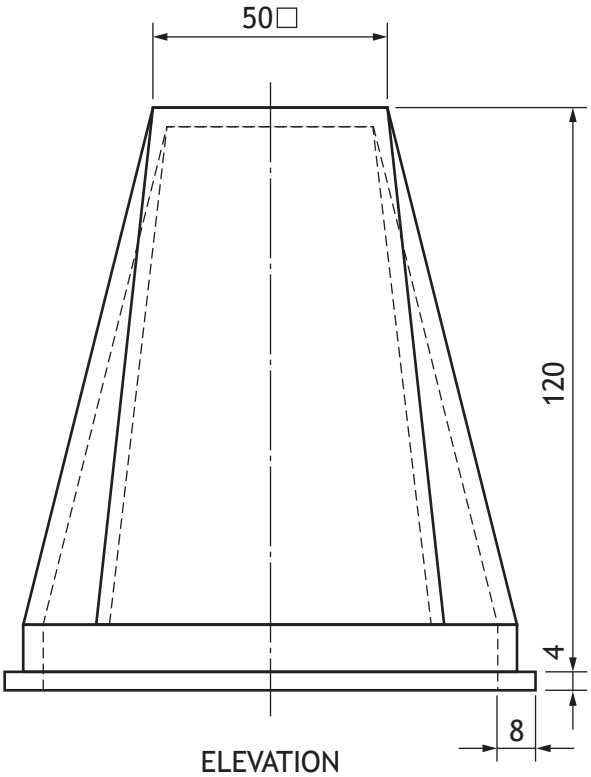

ELEVATION

STAGE 2

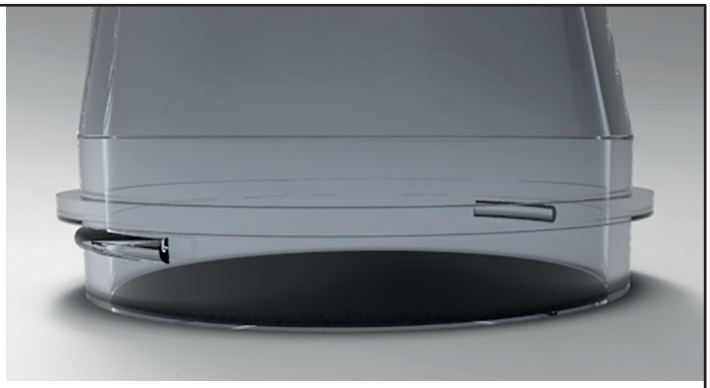

RENDERED ILLUSTRATION

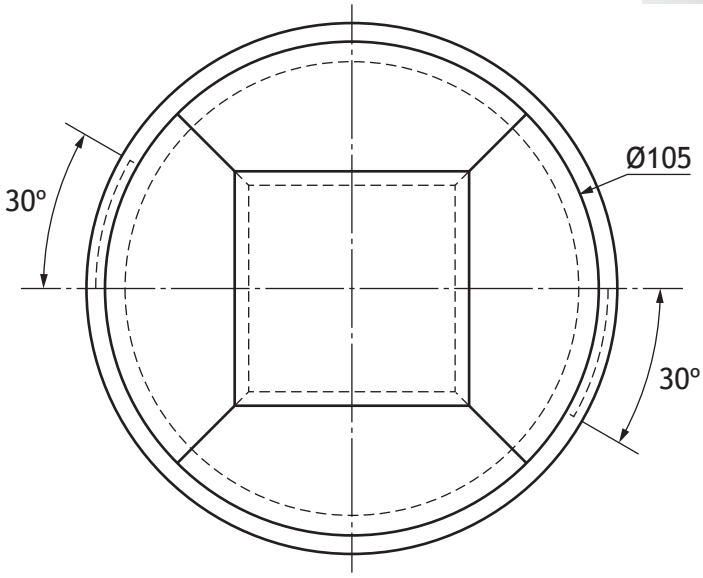

PLAN

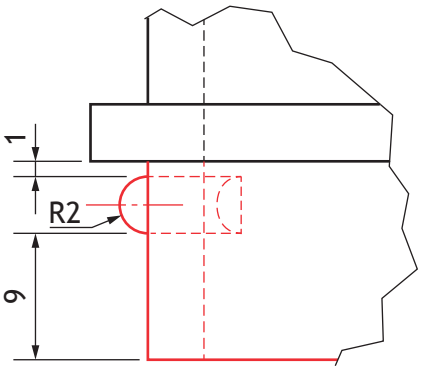

ENLARGEMENT VIEW X

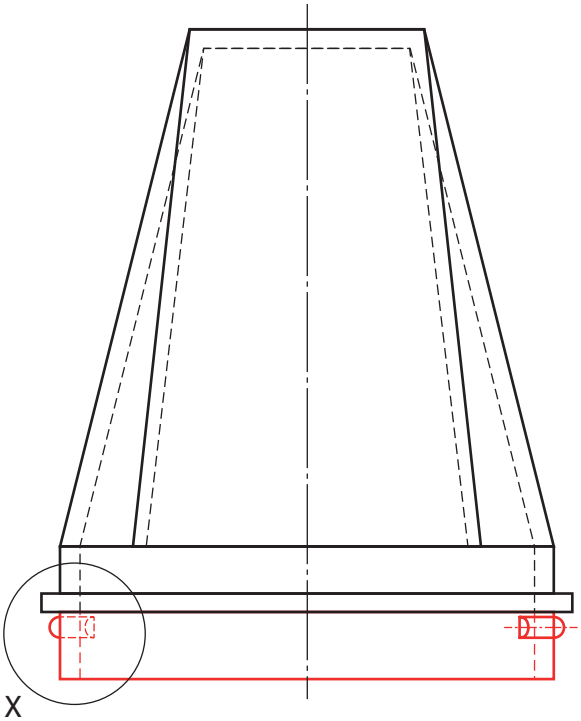

ELEVATION

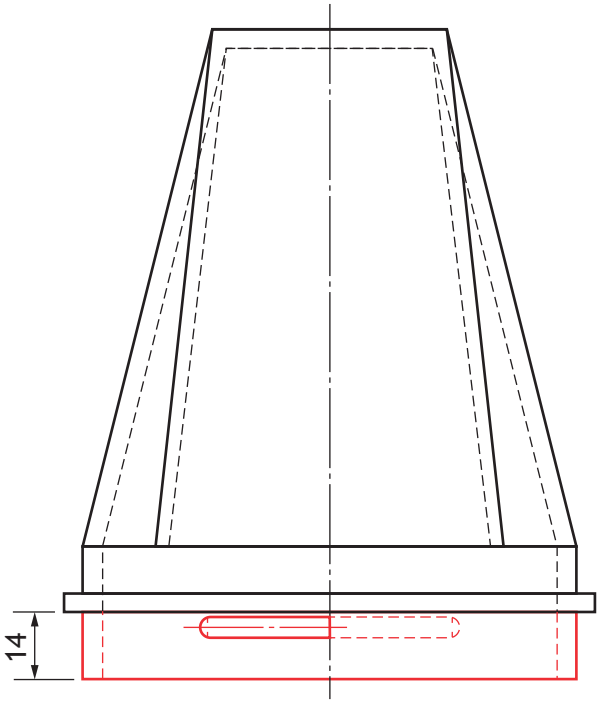

END ELEVATION

WHEEL ASSEMBLY

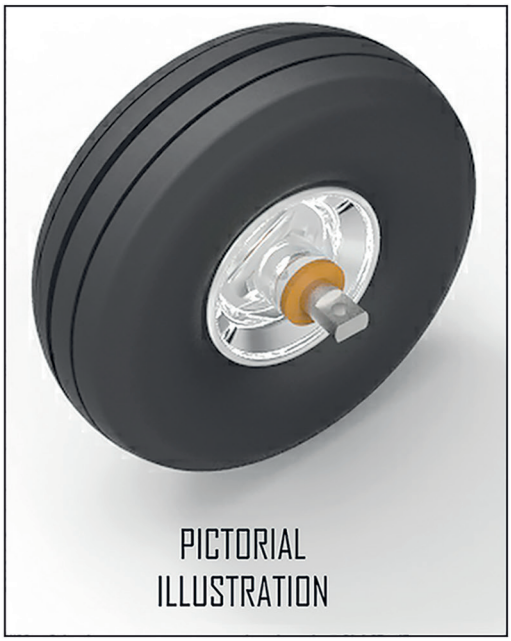

EXPLODED ILLUSTRATION

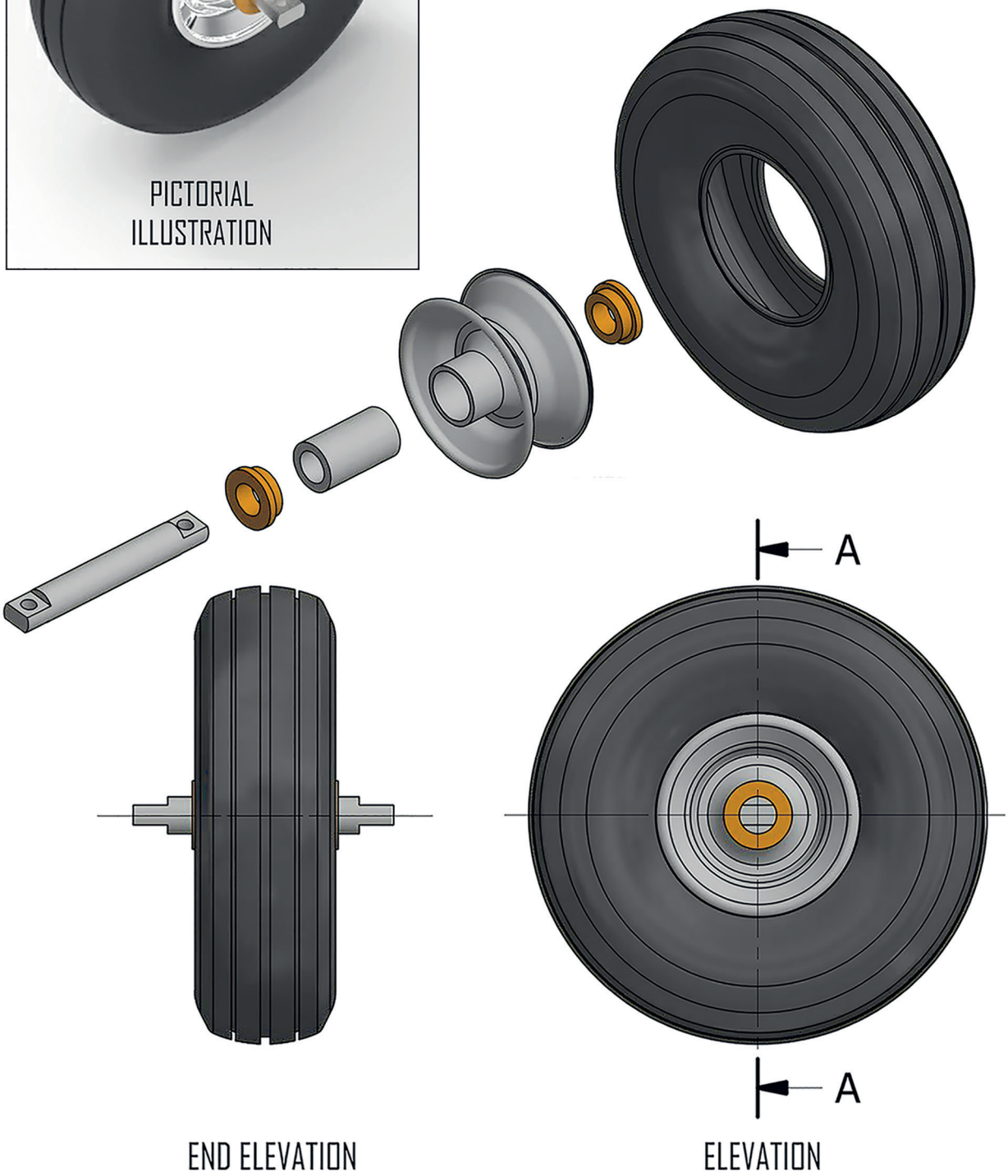

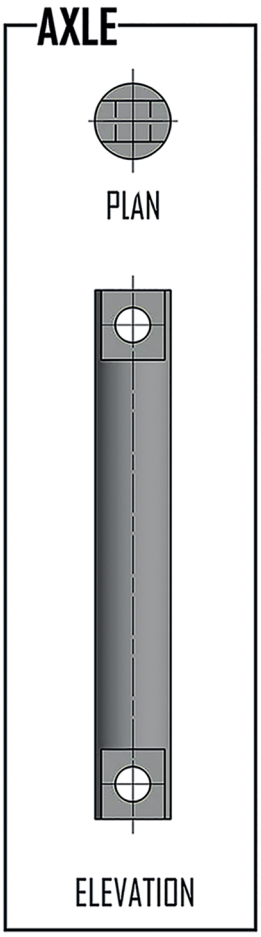
AXLE
PLAN
ELEVATION

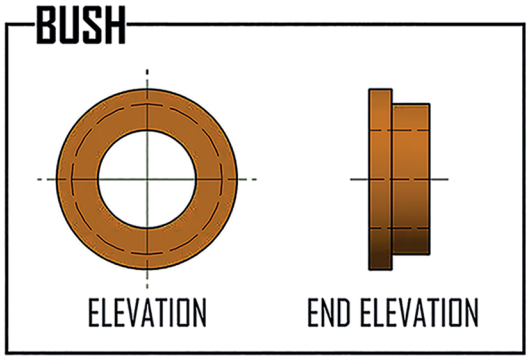
BUSH
ELEVATION
END ELEVATION

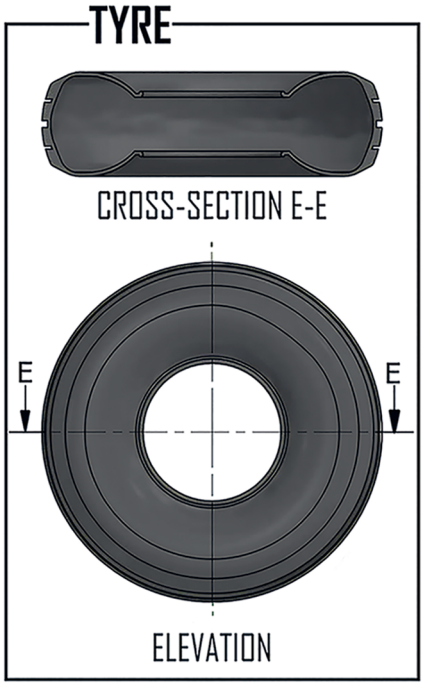
TYRE
CROSS-SECTION E-E
E
E
ELEVATION

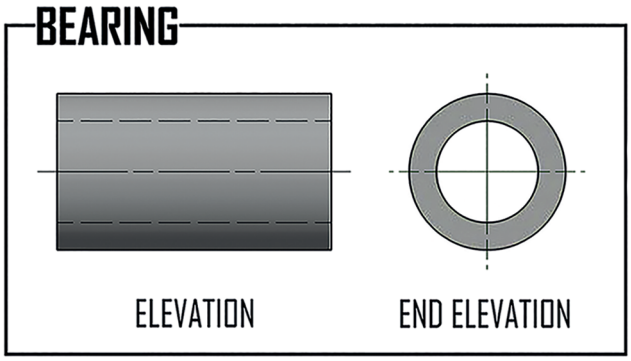
BEARING
ELEVATION
END ELEVATION

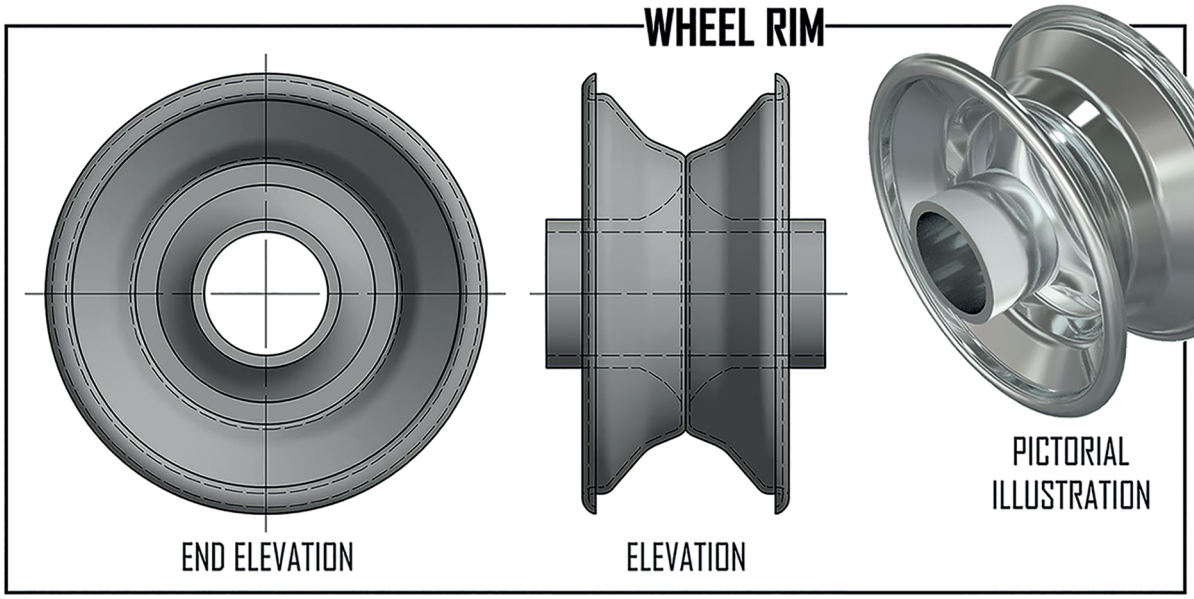
WHEEL RIM
END ELEVATION
ELEVATION
PICTORIAL
ILLUSTRATION

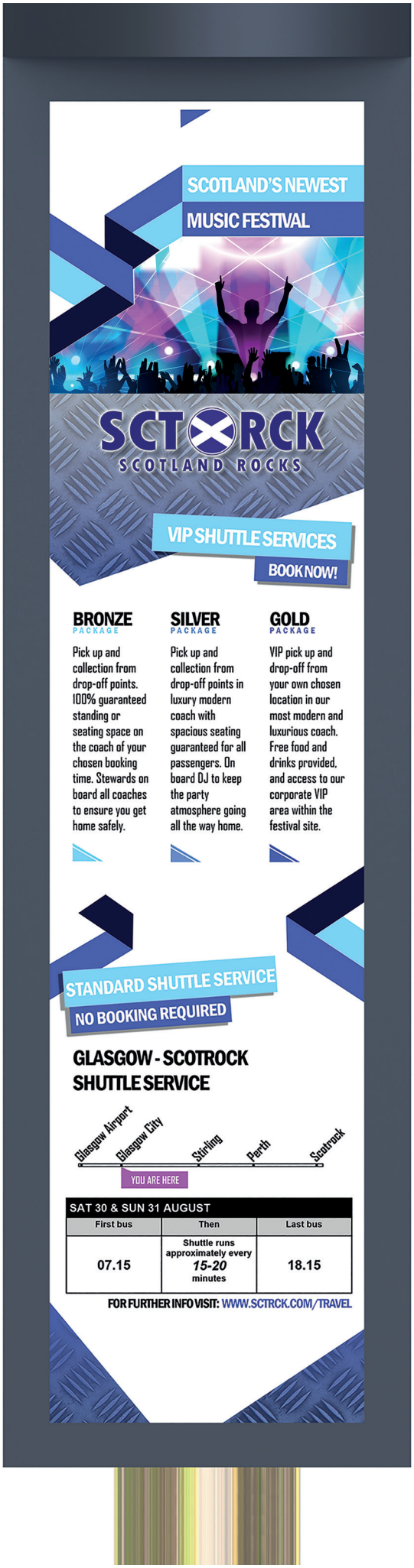

Supplementary sheet for use with question 3 (d)

[BLANK PAGE]

DO NOT WRITE ON THIS PAGE

[BLANK PAGE]

DO NOT WRITE ON THIS PAGE

Acknowledgement of copyright
Question 3(d) ProfyArt/shutterstock.com